Paylaştıralım

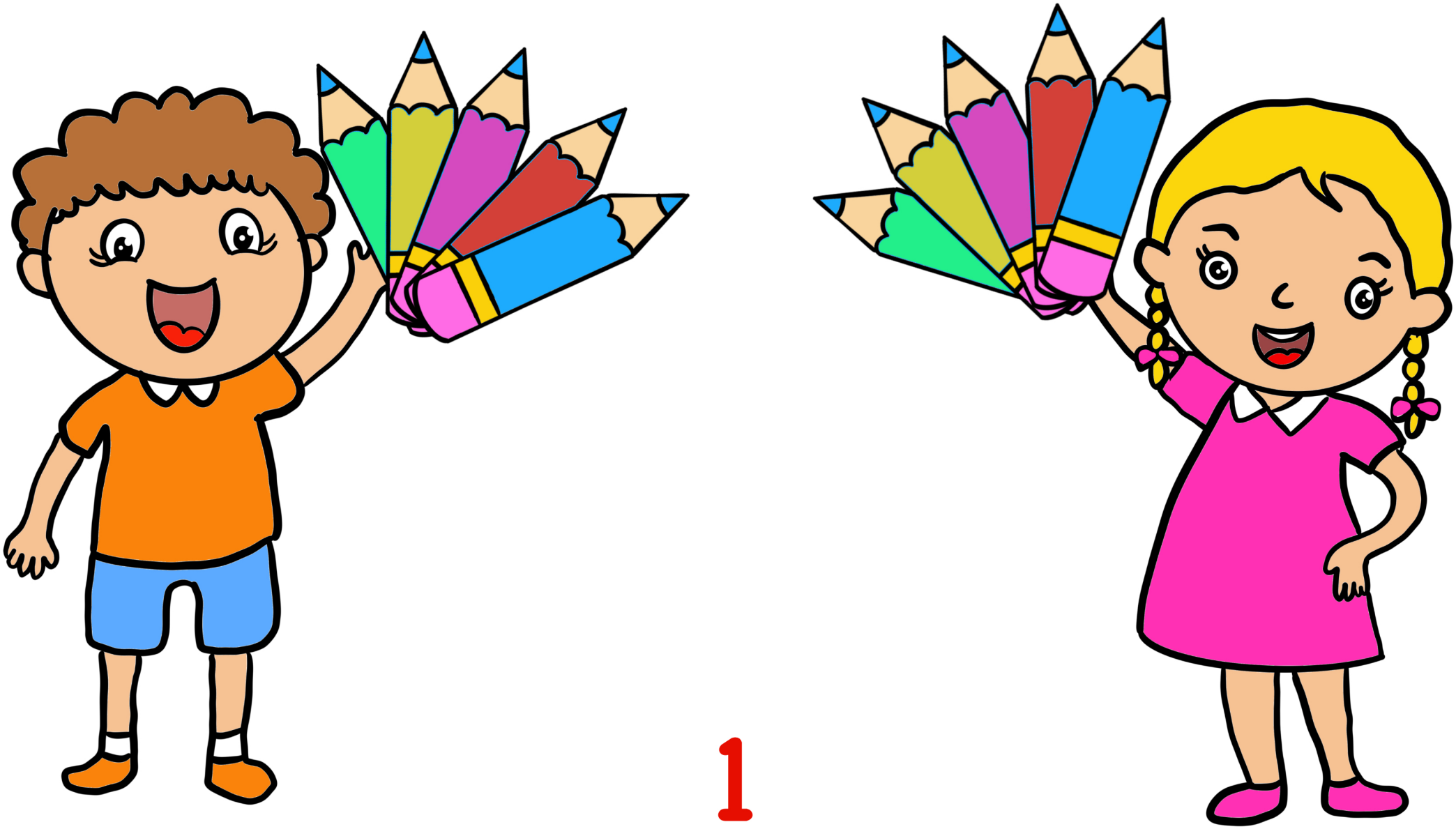

10 kalemi iki çocuğa paylaştıralım.

1

6 kalemi 2 çocuğa eşit olarak paylaştıralım.

www.zehra-ogretmen.com
PDF
PDF indir
@zehra_ogrtmn

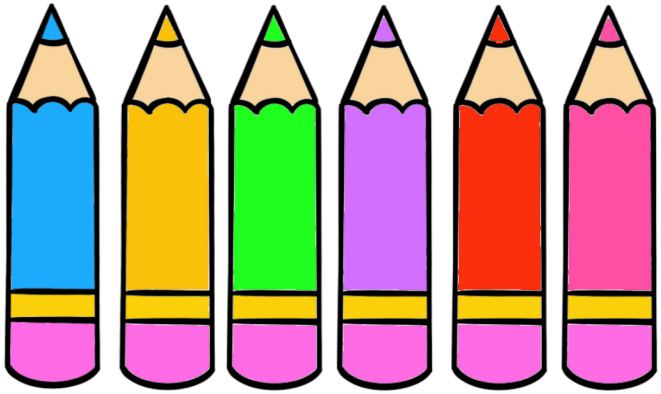

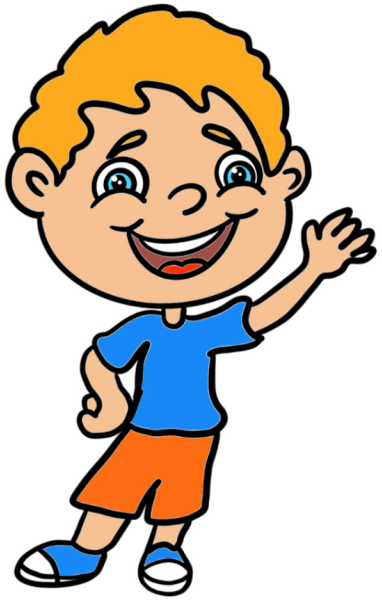

2

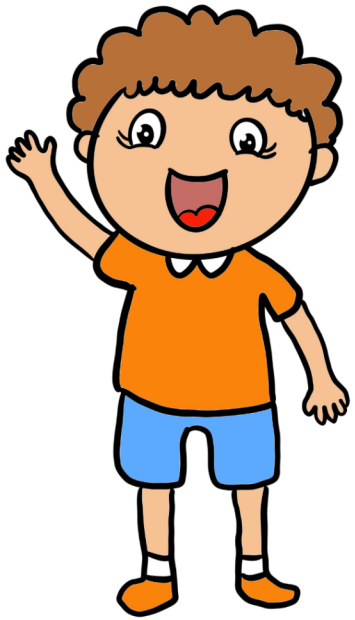

4 kalemi 4 çocuğa eşit olarak paylaştıralım.

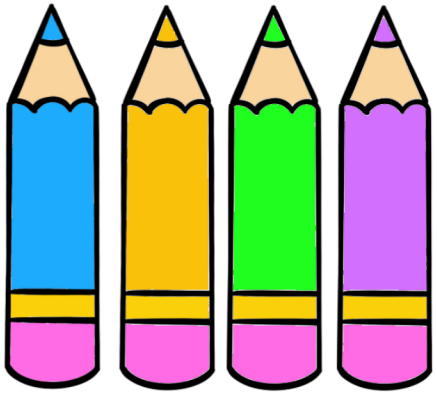

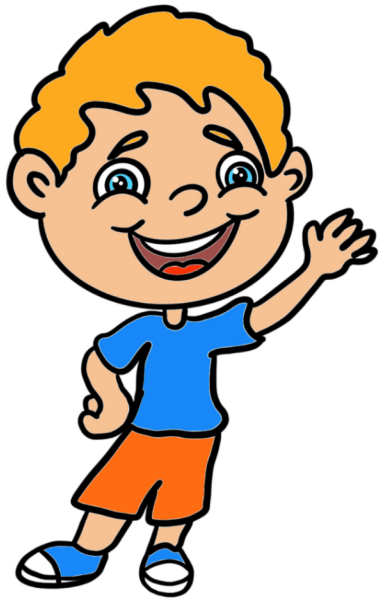

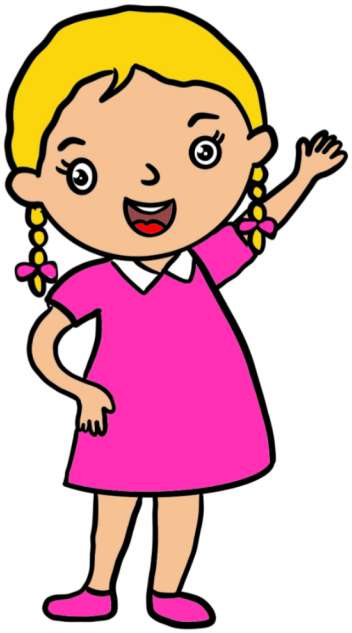

3

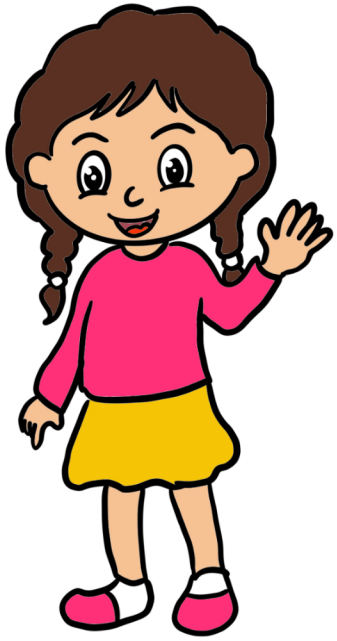

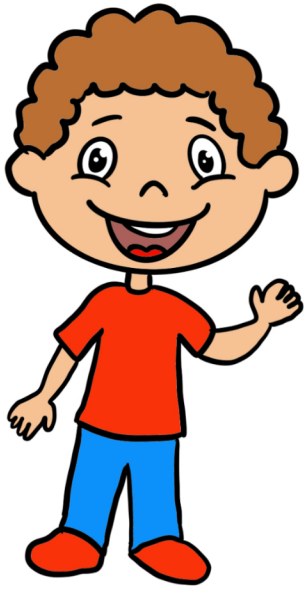

10 kalemi 2 çocuğa eşit olarak paylaştıralım.

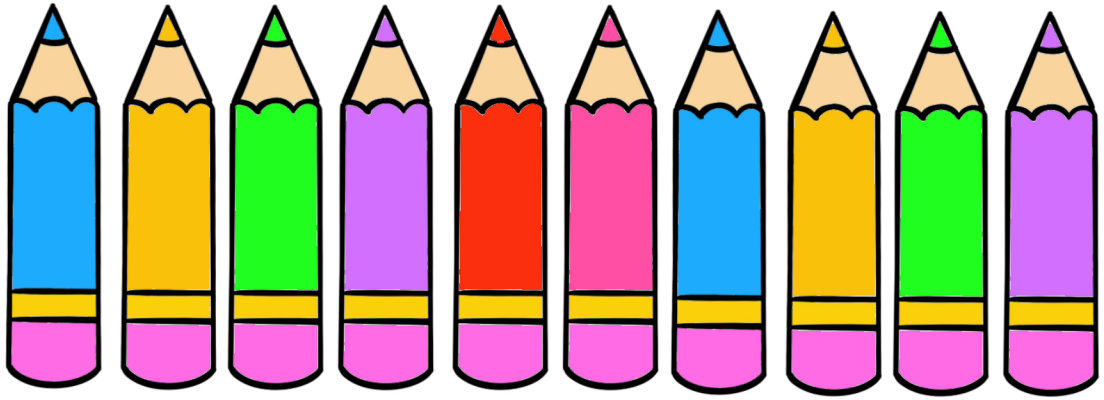

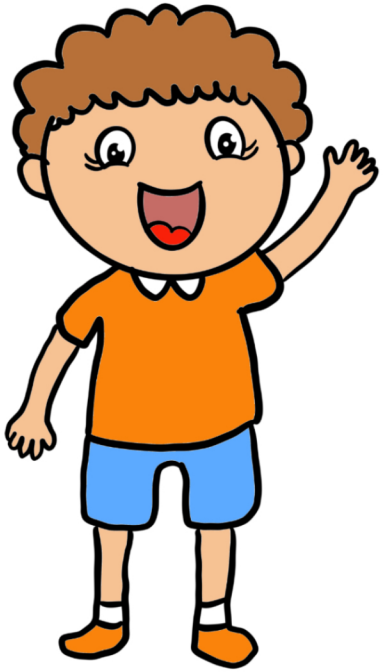

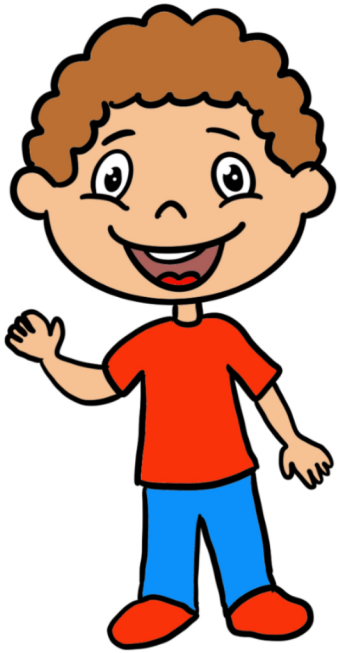

4

8 kalemi 4 çocuğa eşit olarak paylaştıralım.

www.zehra-ogretmen.com
PDF indir
@zehra_ogrtmn

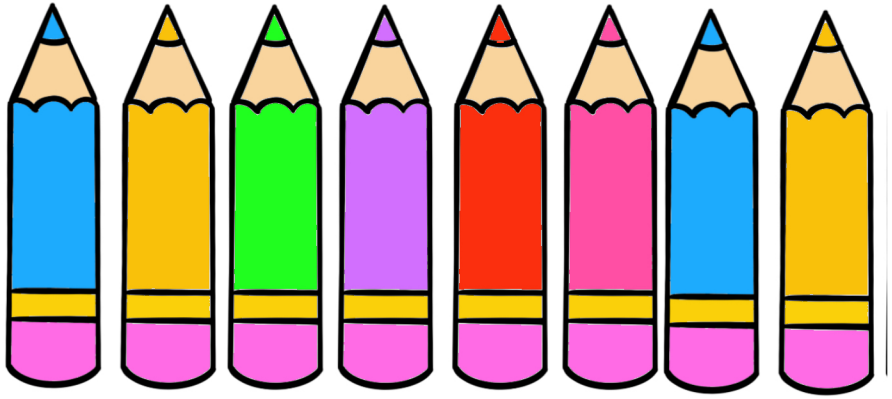

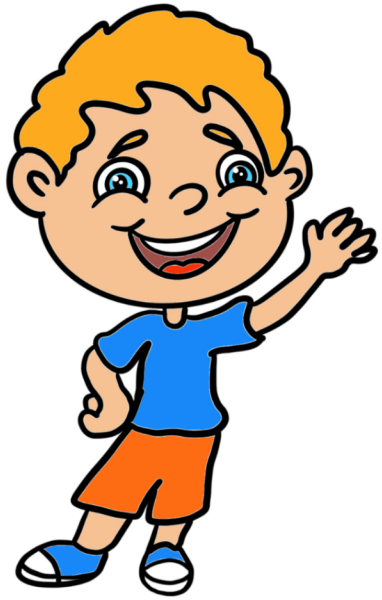

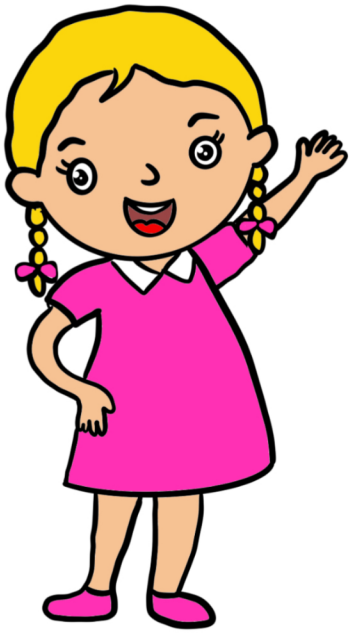

5

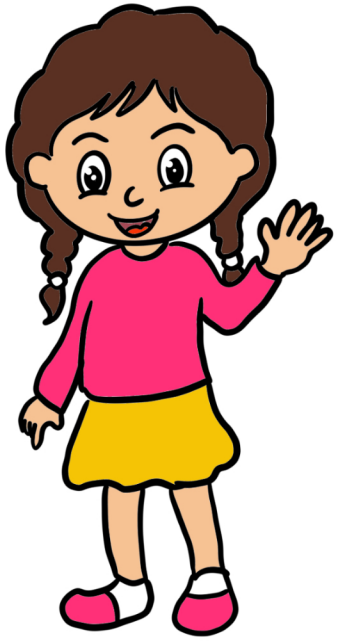

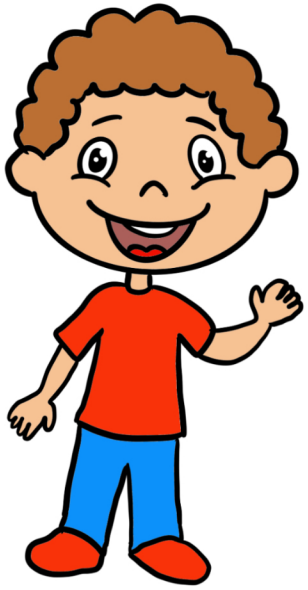

20 kalemi 5 çocuğa eşit olarak paylaştıralım.

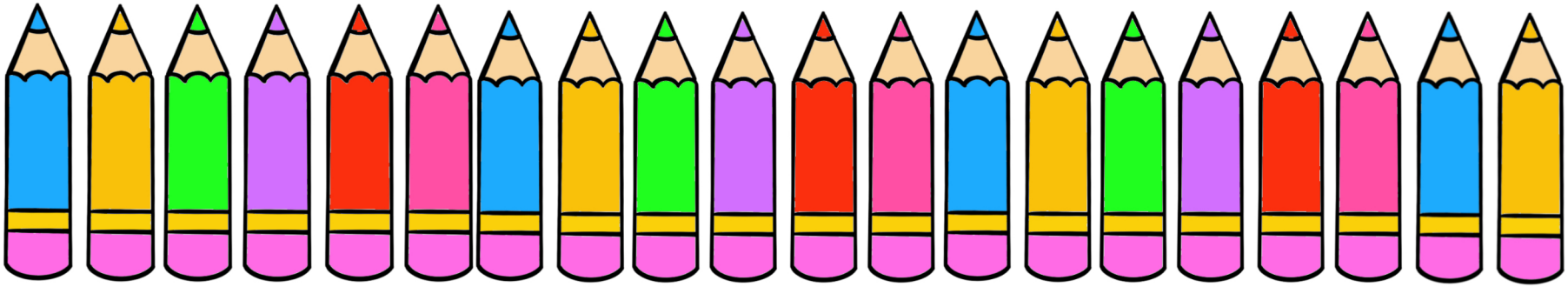

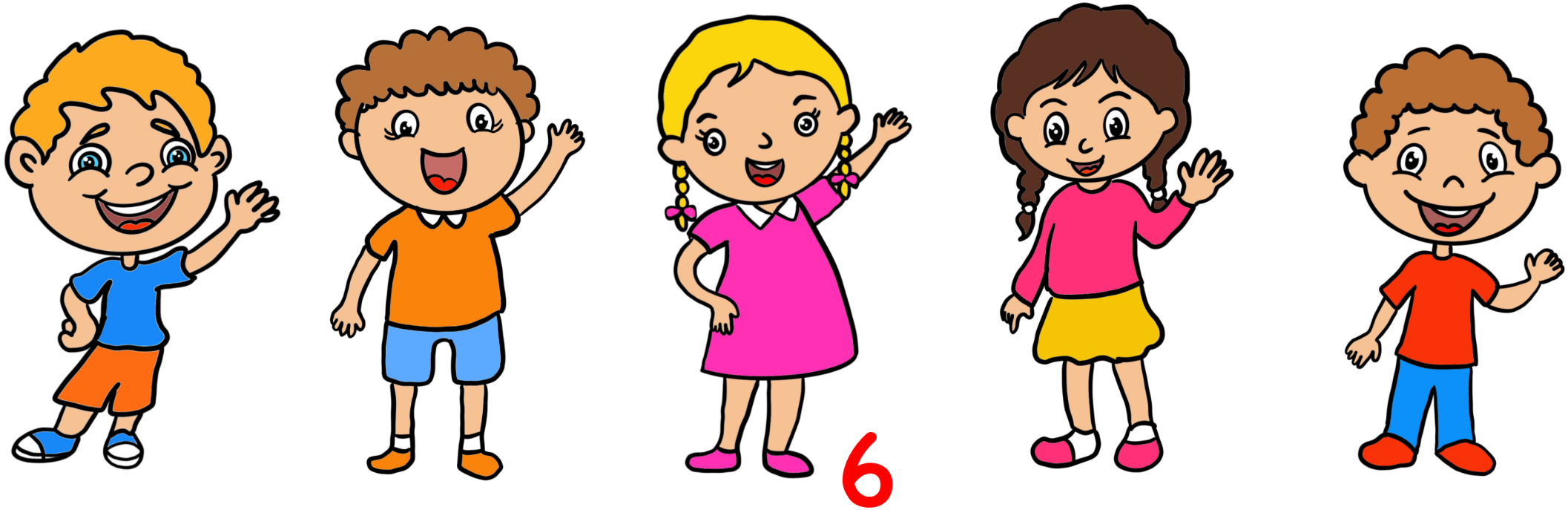

www.zehra-ogretmen.com
PDF
PDF indir
@zehra_ogrtmn

10 kalemi 5 çocuğa eşit olarak paylaştıralım.

www.zehra-ogretmen.com
PDF
PDF indir
@zehra_ogrtmn

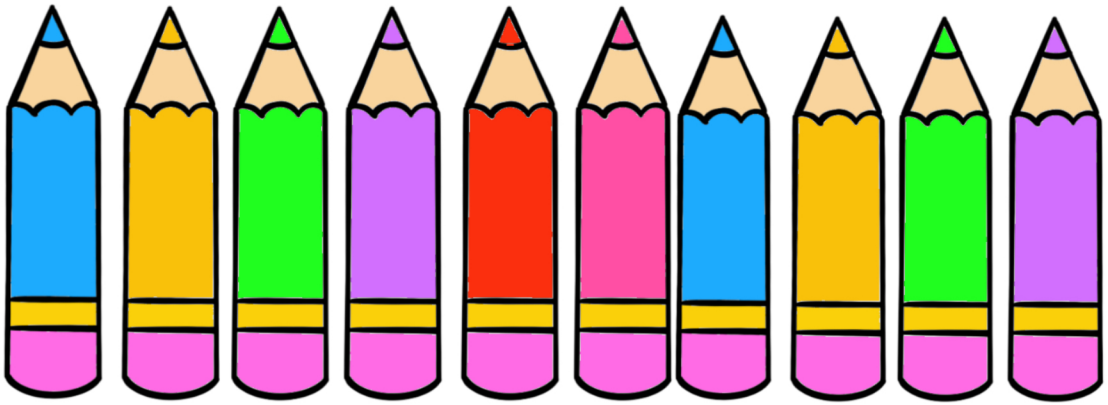

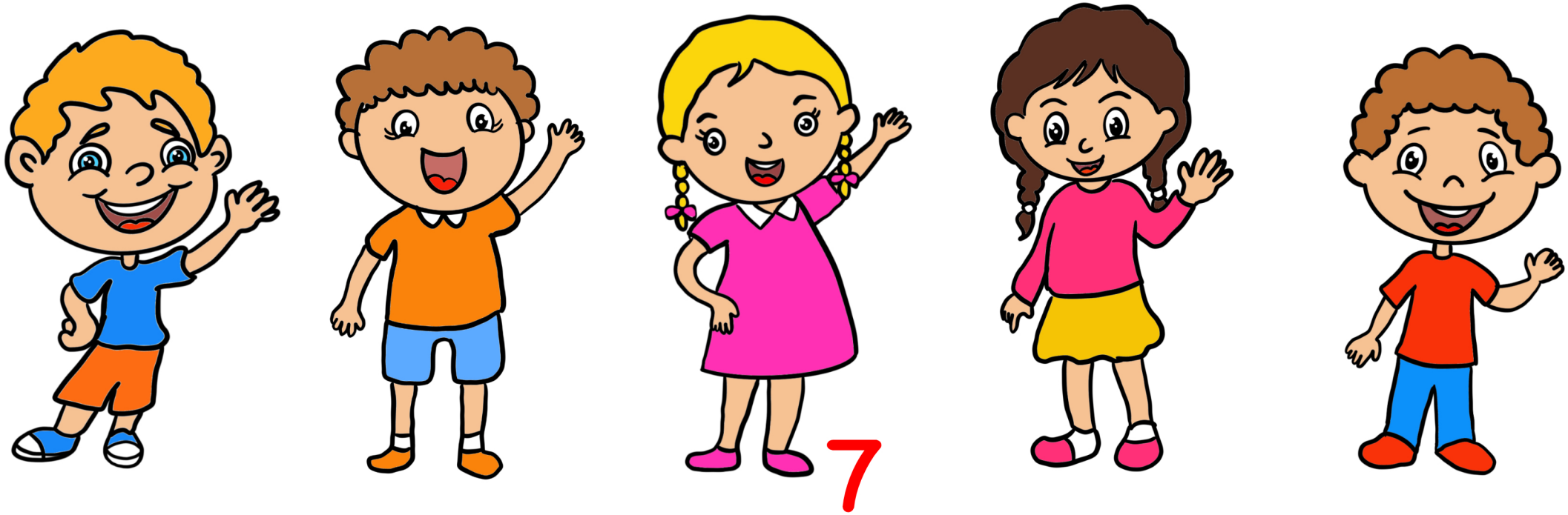

12 kalemi 2 çocuğa eşit olarak paylaştıralım.

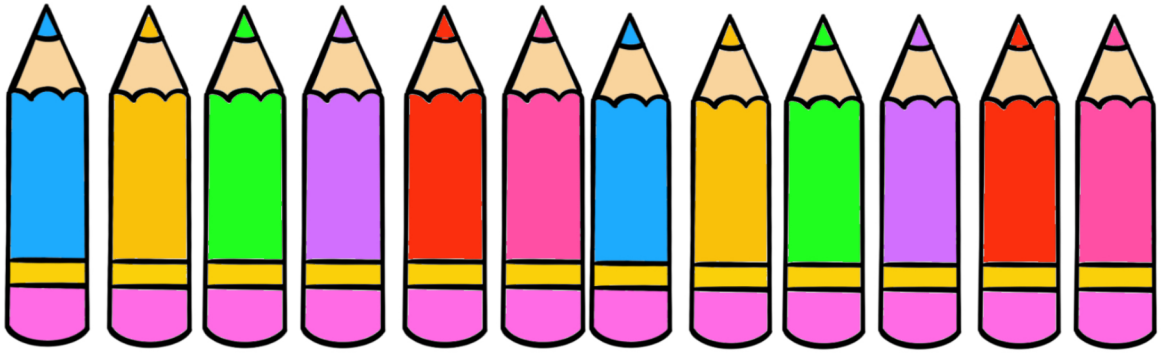

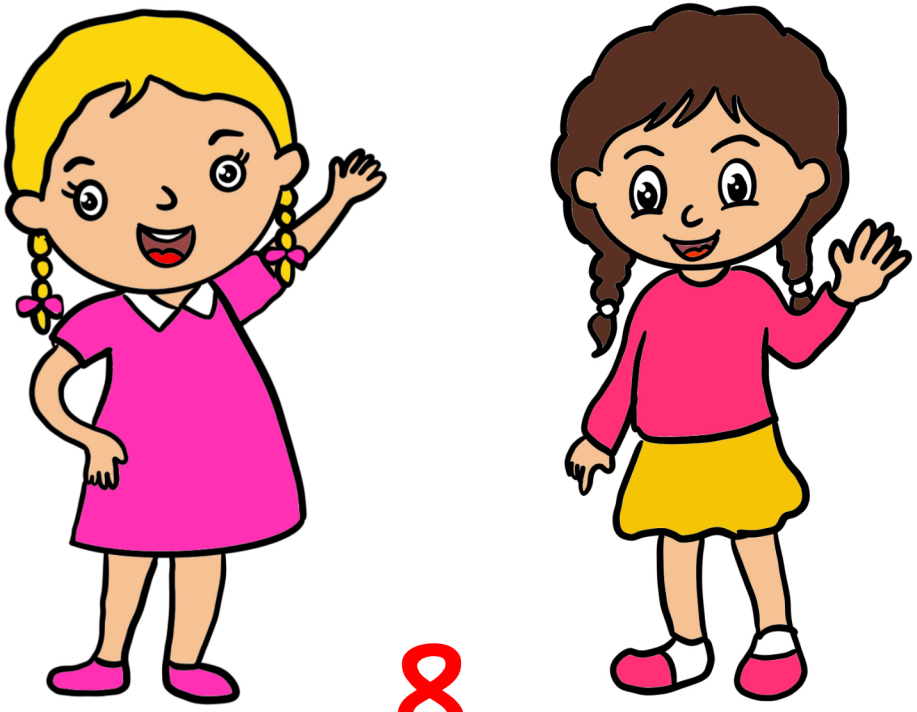

8

12 kalemi 3 çocuğa eşit olarak paylaştıralım.

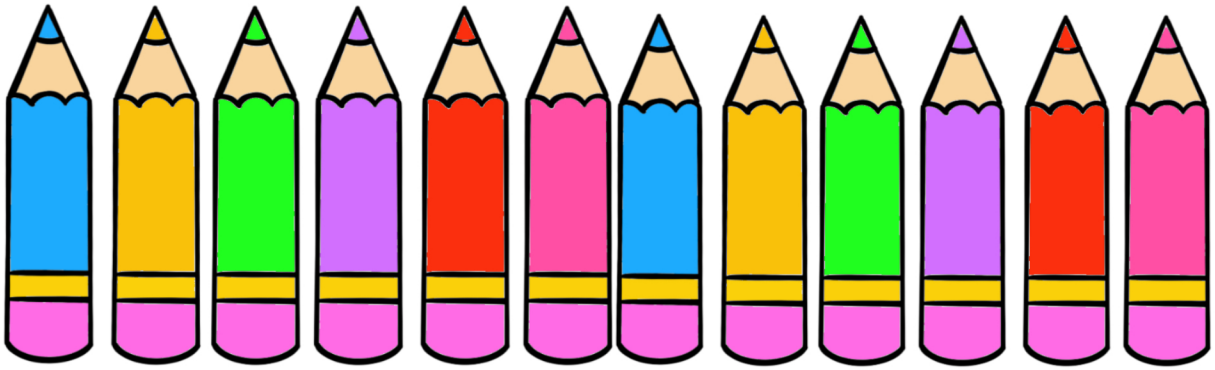

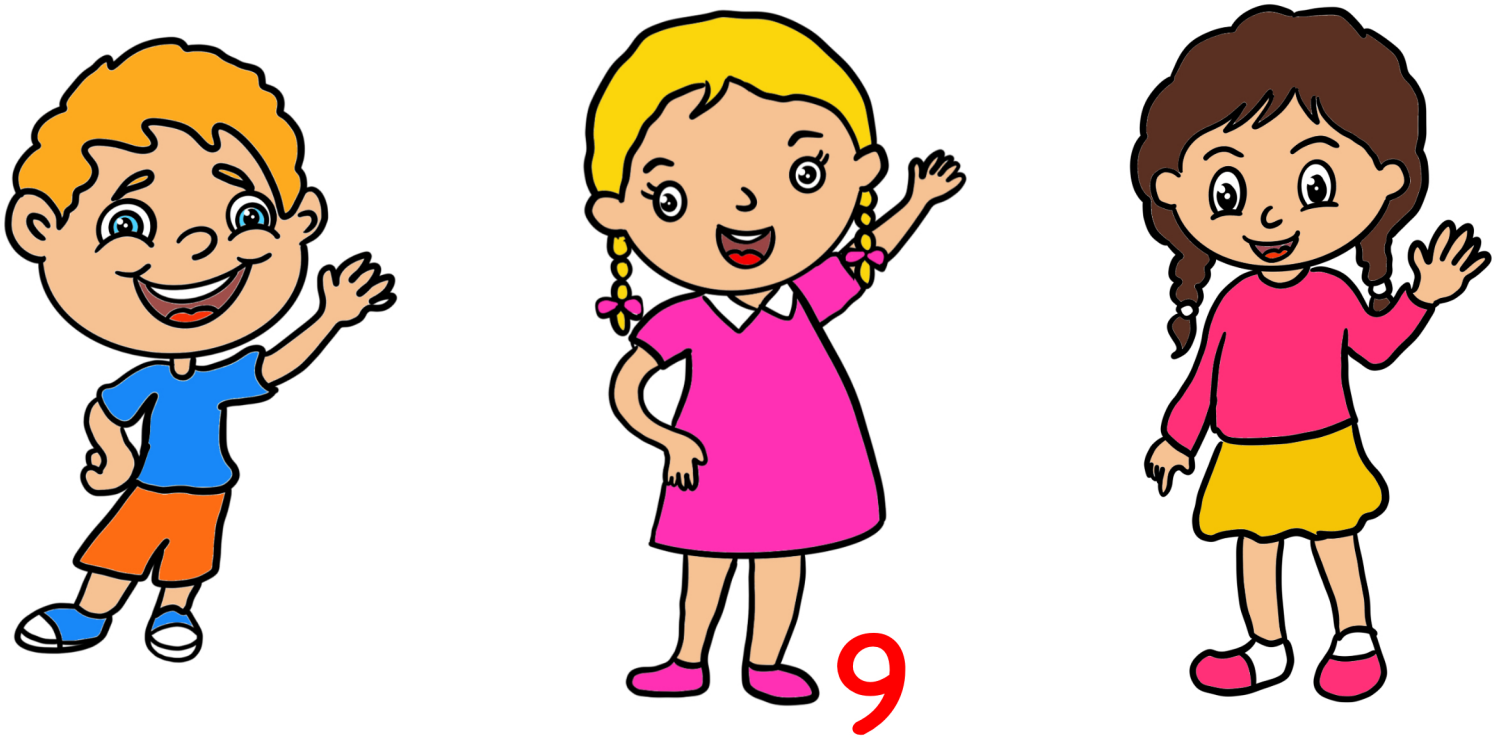

www.zehra-ogretmen.com
PDF indir
@zehra_ogrtmn

18 kalemi 4 çocuğa eşit olarak paylaştıralım.

www.zehra-ogretmen.com
PDF
PDF indir
@zehra_ogrtmn

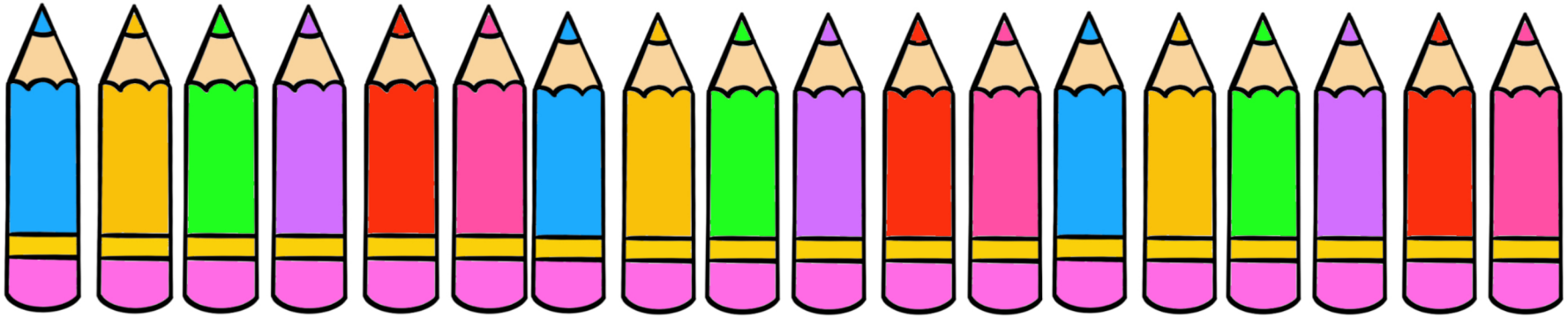

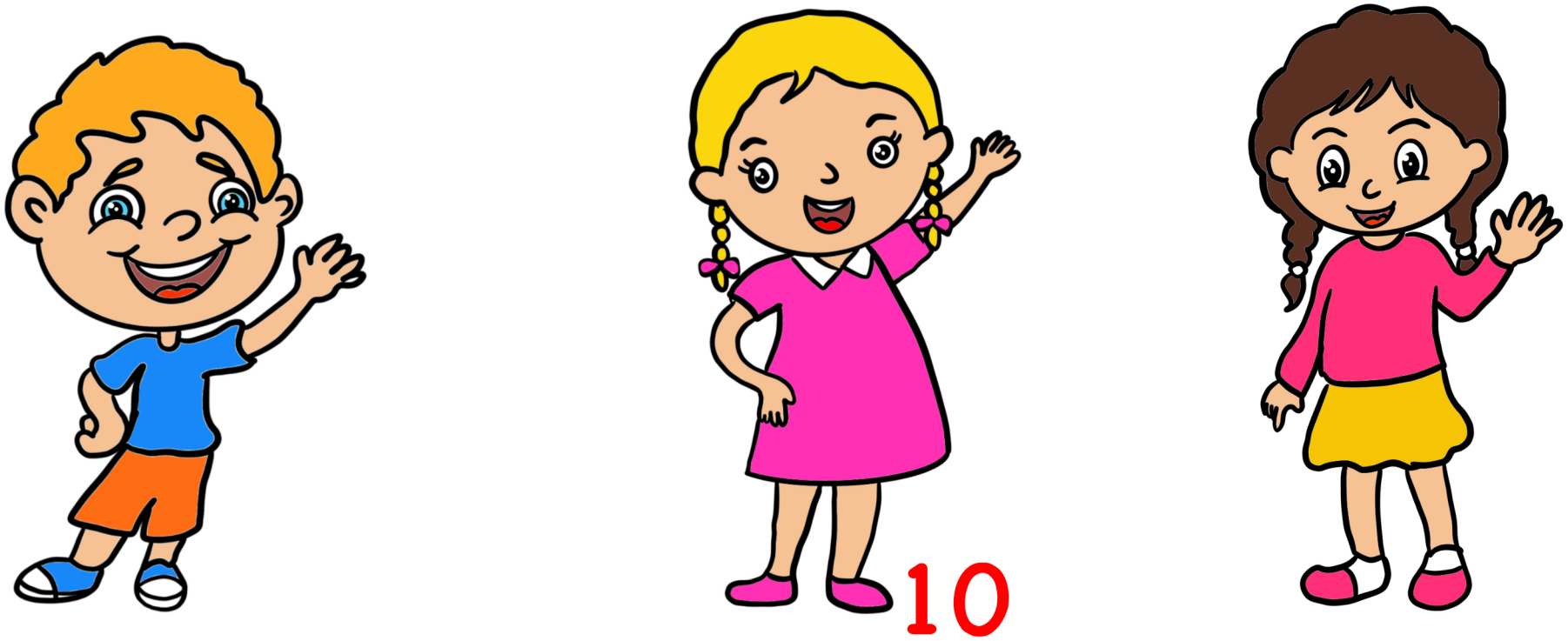

16 kalemi 4 çocuğa eşit olarak paylaştıralım.

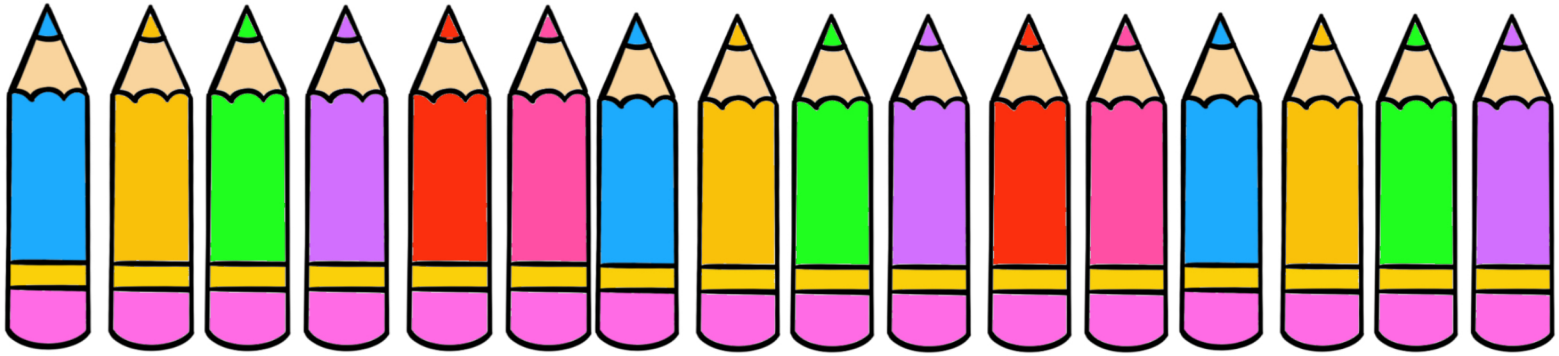

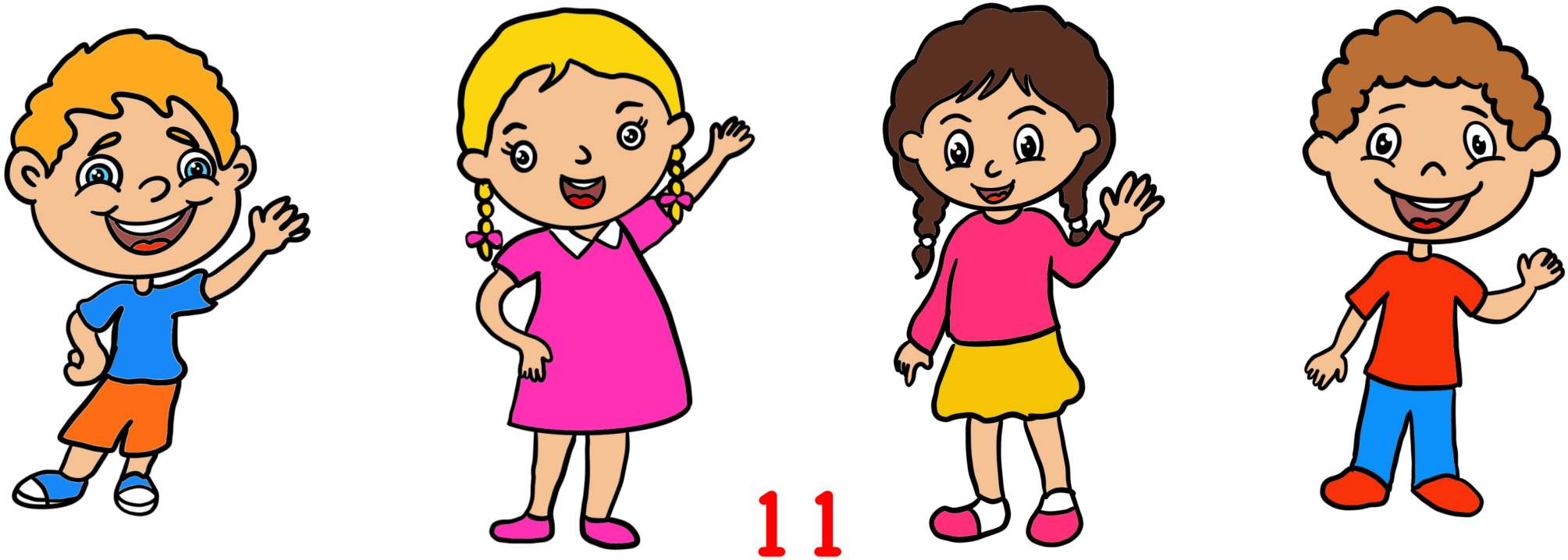

www.zehra-ogretmen.com
PDF
PDF indir
@zehra_ogrtmn

11

12 kalemi 4 çocuğa eşit olarak paylaştıralım.

www.zehra-ogretmen.com
PDF
PDF indir
@zehra_ogrtmn

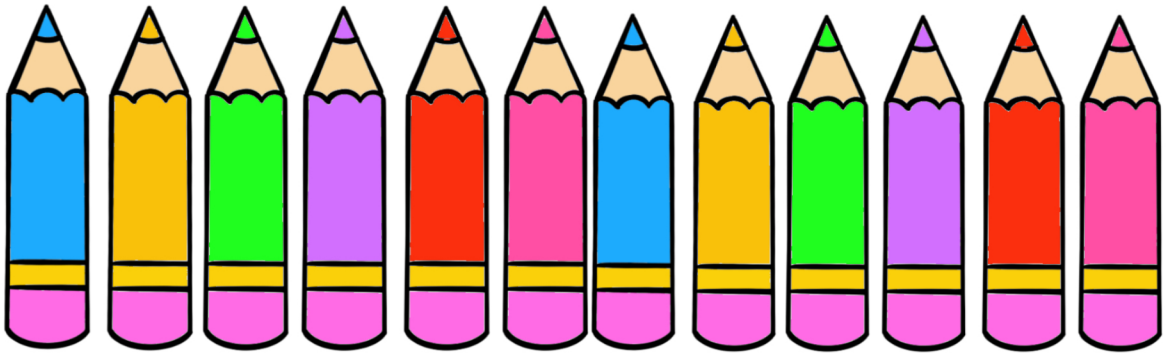

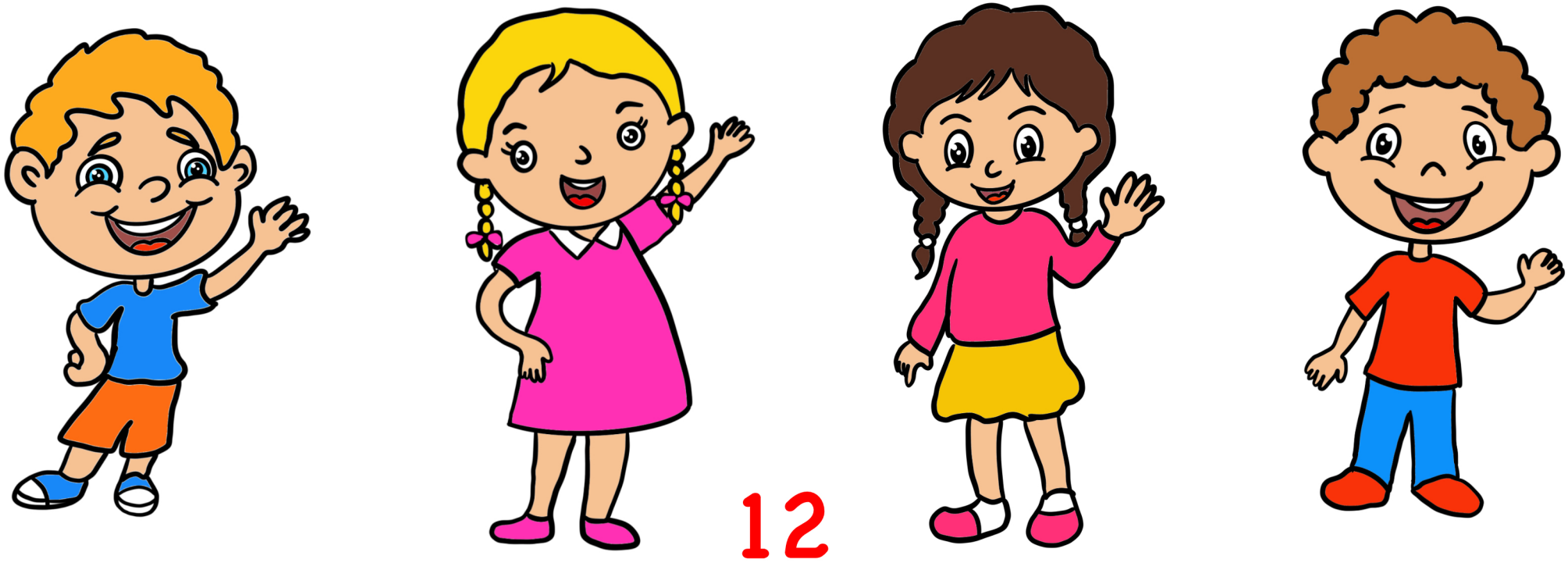

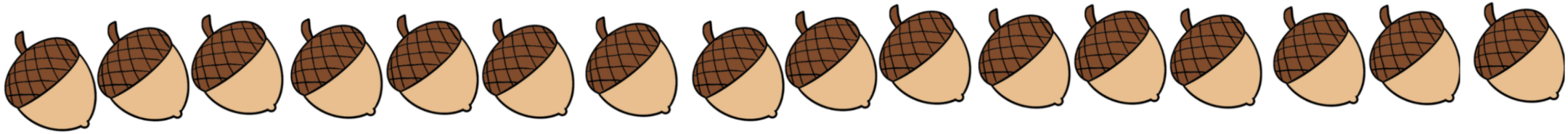

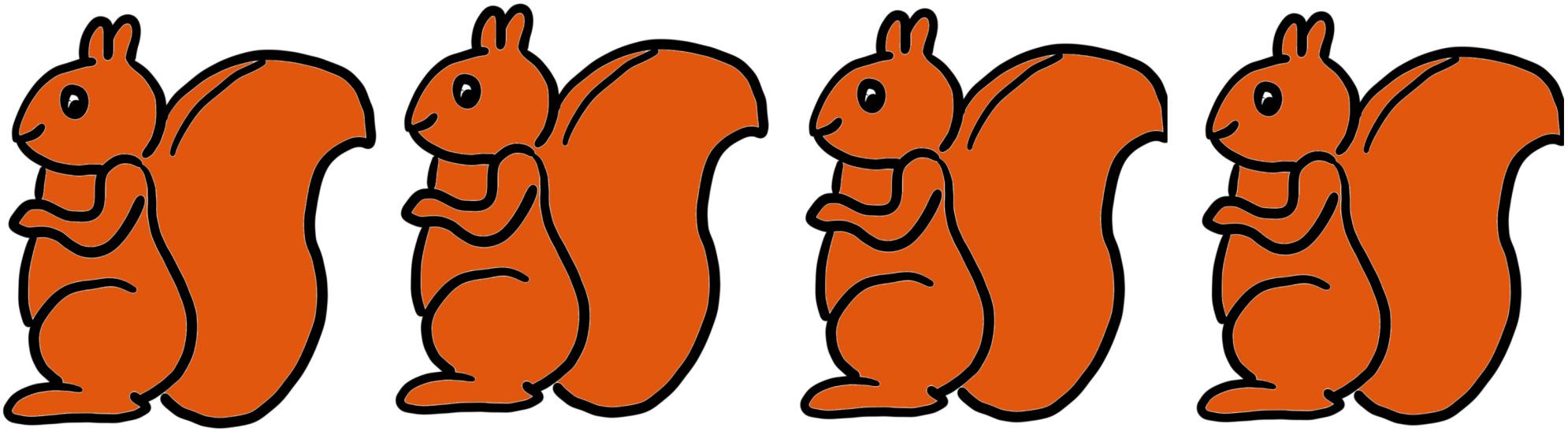

16 palamutu 4 sincap eşit olarak paylaşacaktır. Her sincaba kaç fındık düşer?

13

15 palamutu 3 sincap eşit olarak paylaşacaktır. Her sincaba kaç fındık düşer?

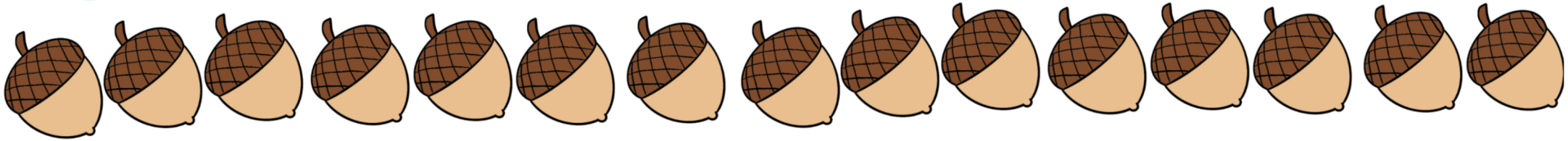

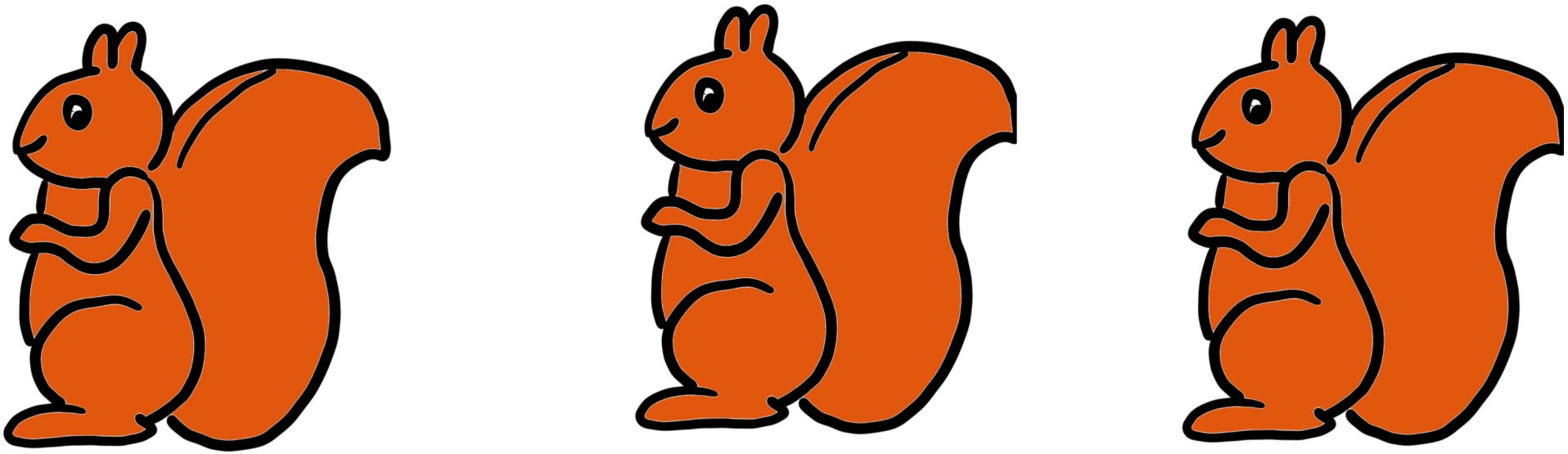

14

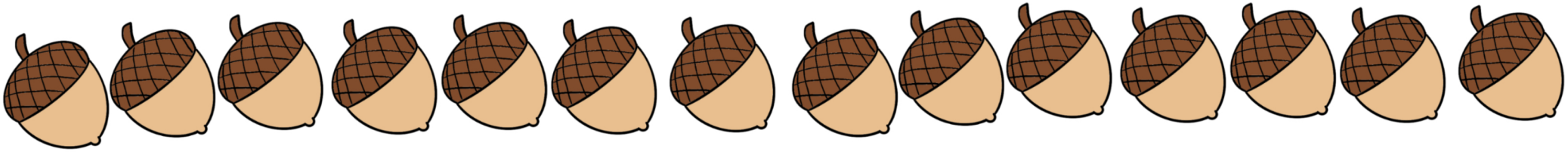

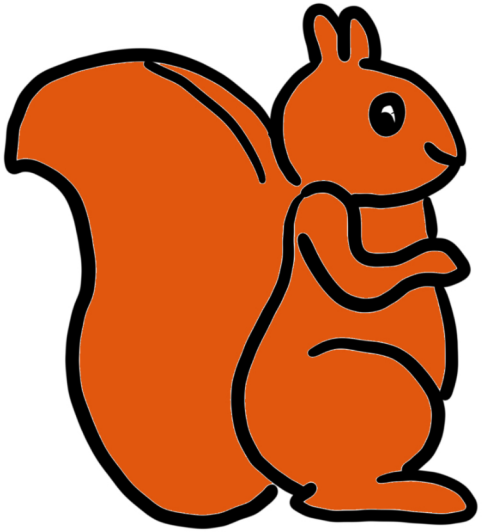

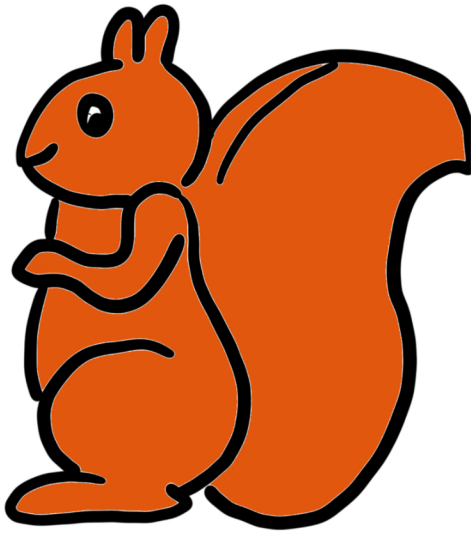

14 palamutu 2 sincap eşit olarak paylaşacaktır. Her sincaba kaç fındık düşer?

15

8 palamutu 4 sincap eşit olarak paylaşacaktır. Her sincaba kaç fındık düşer?

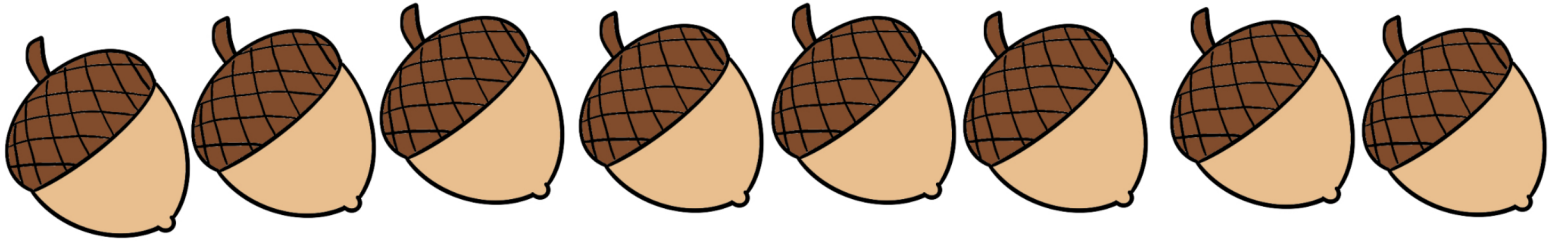

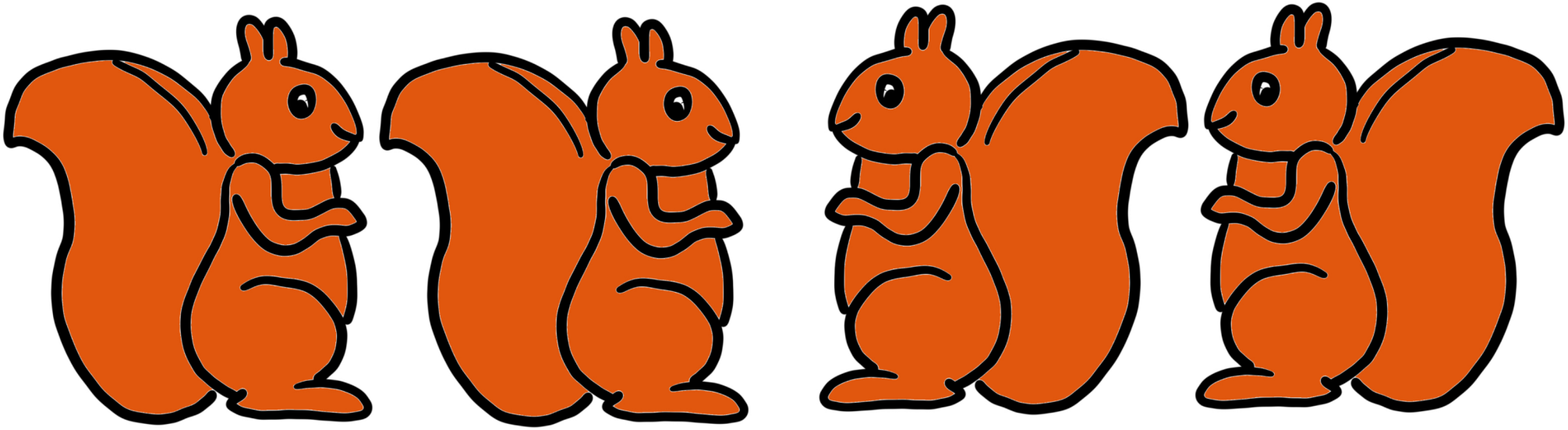

16

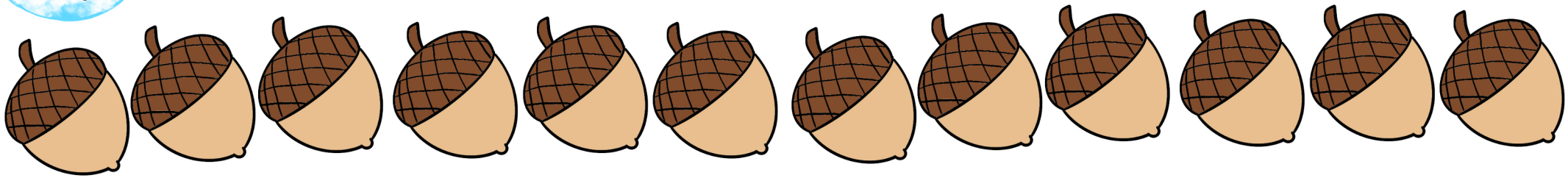

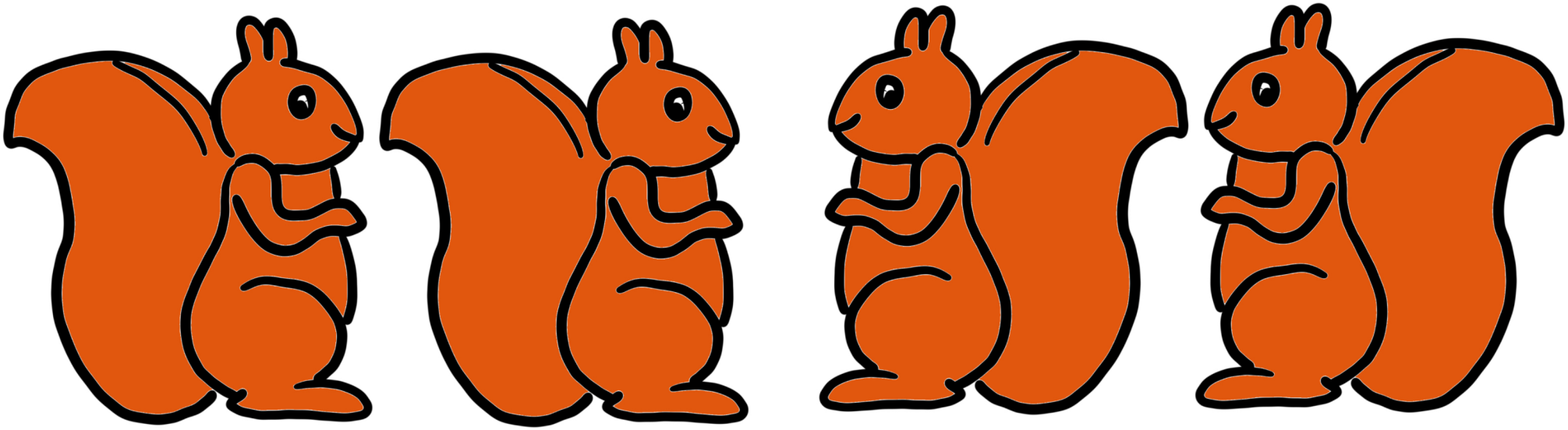

12 palamutu 4 sincap eşit olarak paylaşacaktır. Her sincaba kaç fındık düşer?

17

3 çiçeği 3 vazoya eşit olarak paylaştıralım.

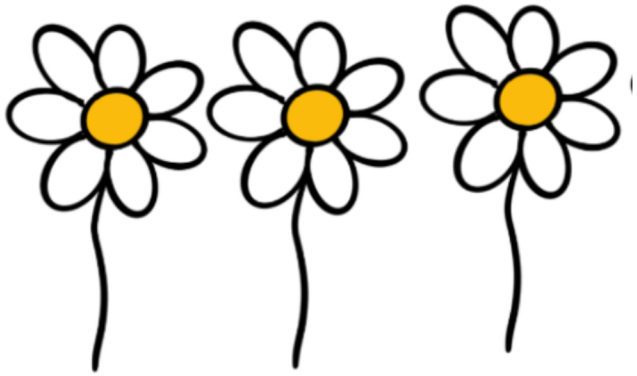

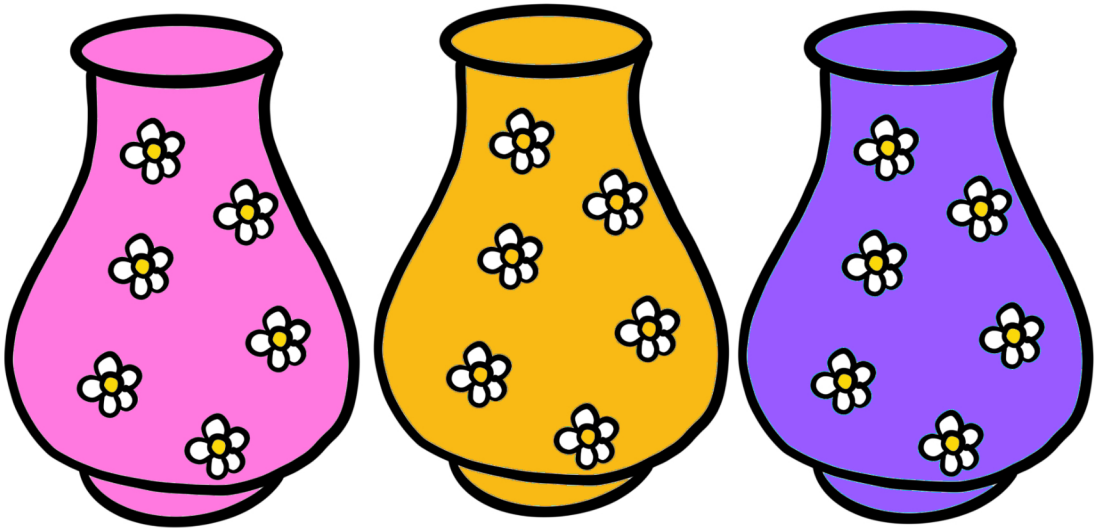

18

www.zehra-ogretmen.com
PDF indir
@zehra_ogrtmn

15 çiçeği 5 vazoya eşit olarak paylaştıralım.

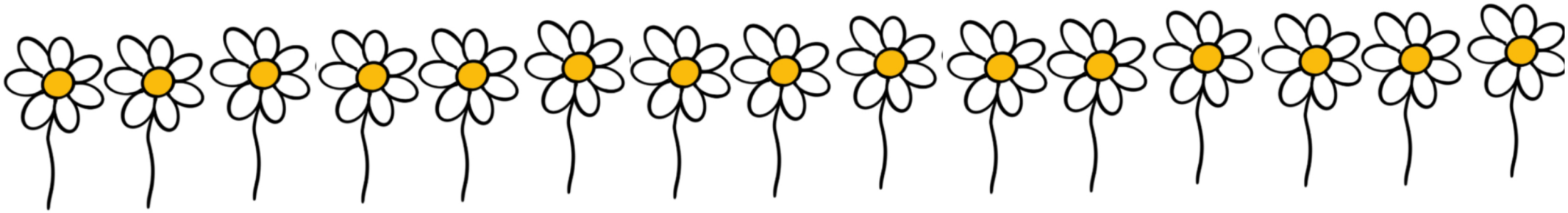

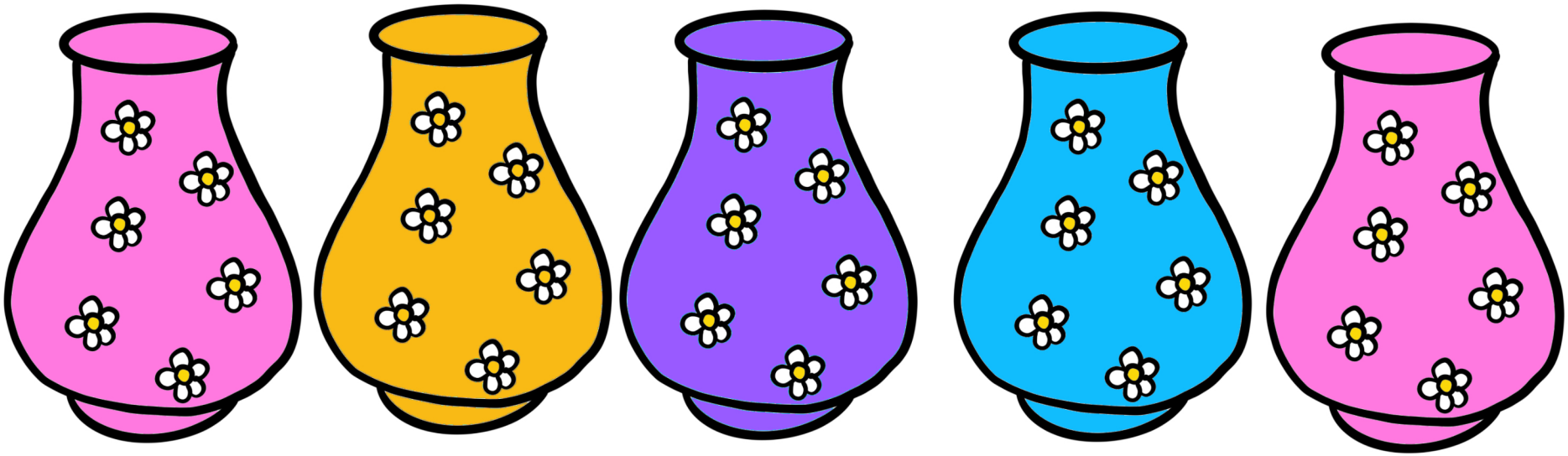

19

www.zehra-ogretmen.com
PDF
PDF indir
@zehra_ogrtmn

10 çiçeği 2 vazoya eşit olarak paylaştıralım.

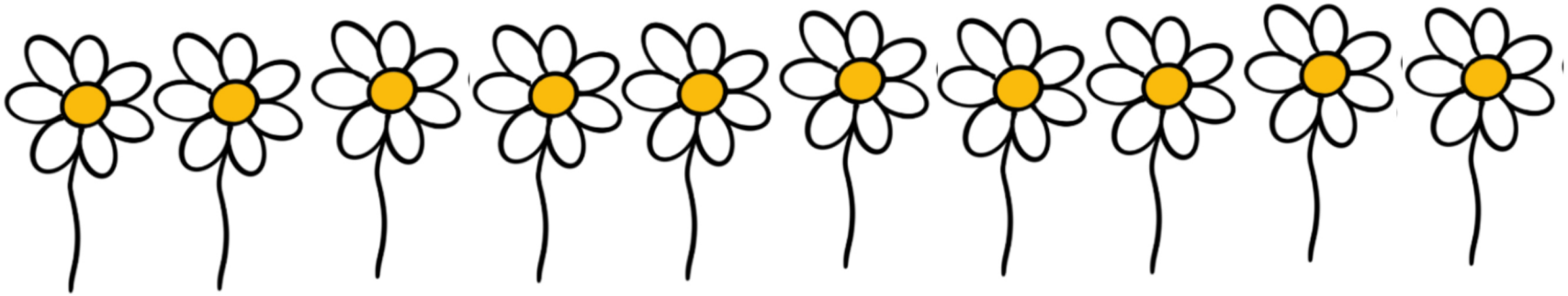

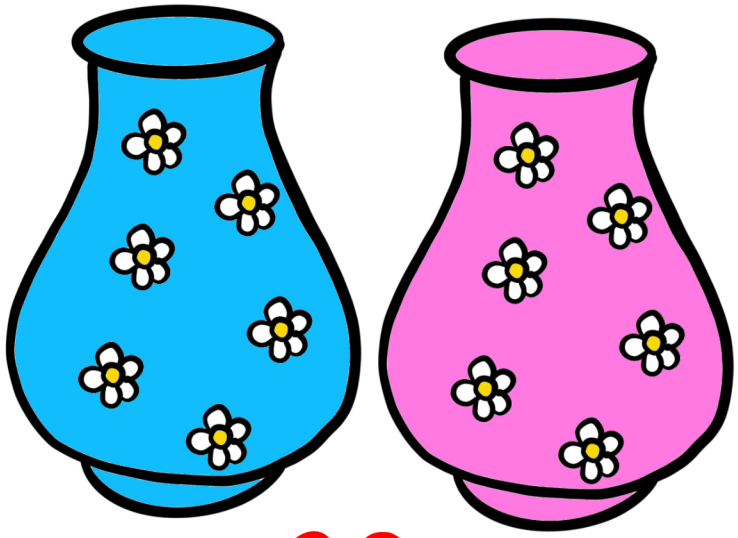

20

8 çiçeği 4 vazoya eşit olarak paylaştıralım.

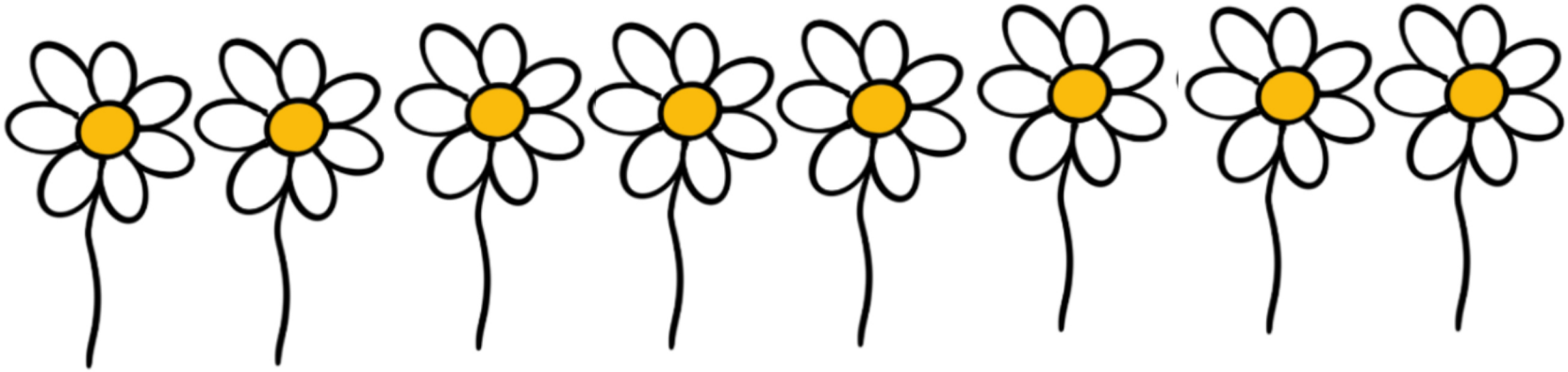

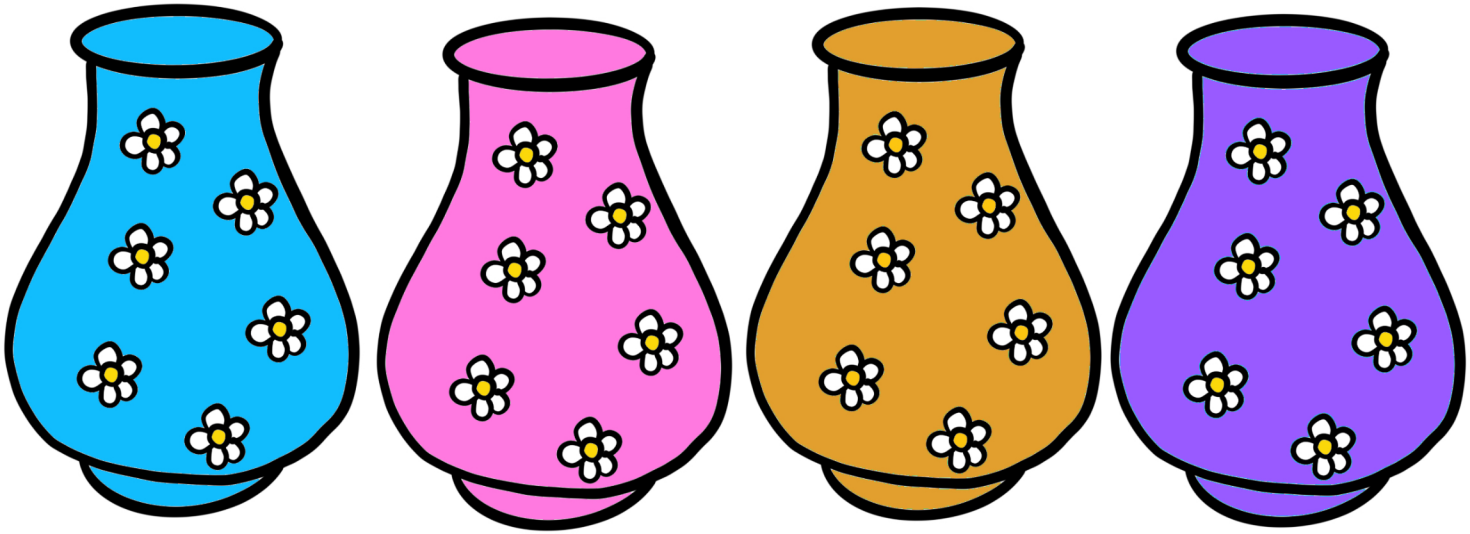

21

www.zehra-ogretmen.com
PDF
PDF indir
@zehra_ogrtmn

14 çiçeği 2 vazoya eşit olarak paylaştıralım.

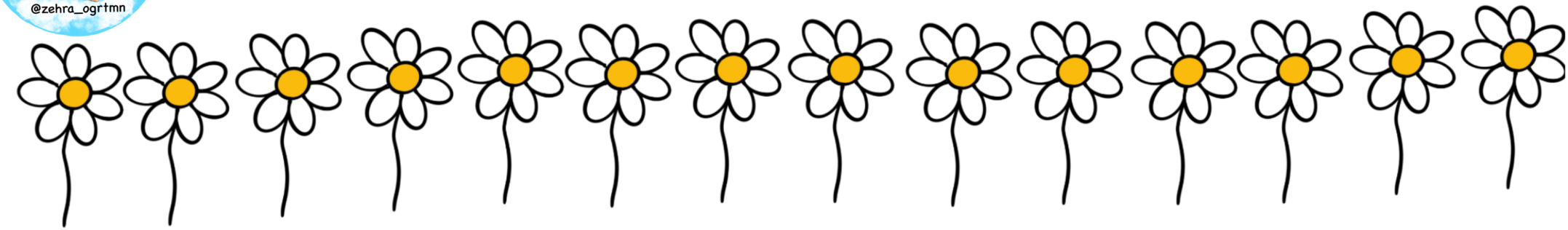

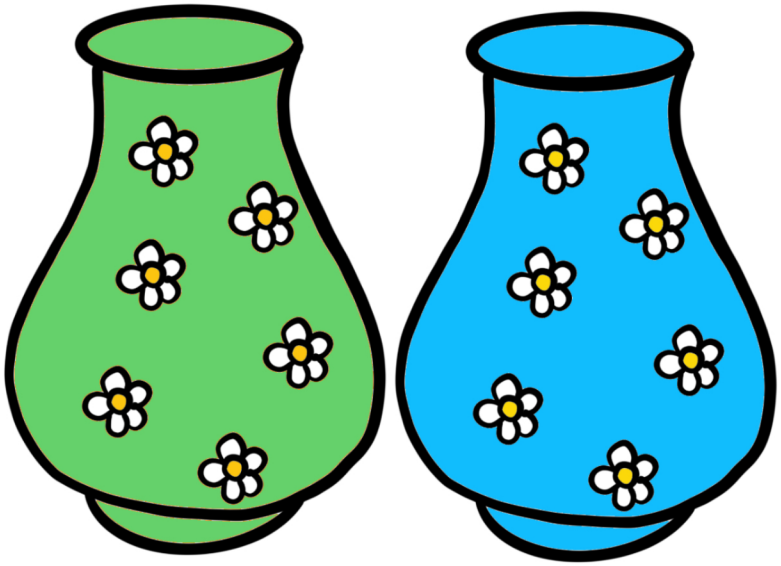

22

www.zehra-ogretmen.com
PDF
PDF indir
@zehra_ogrtmn

20 çiçeği 5 vazoya eşit olarak paylaştıralım.

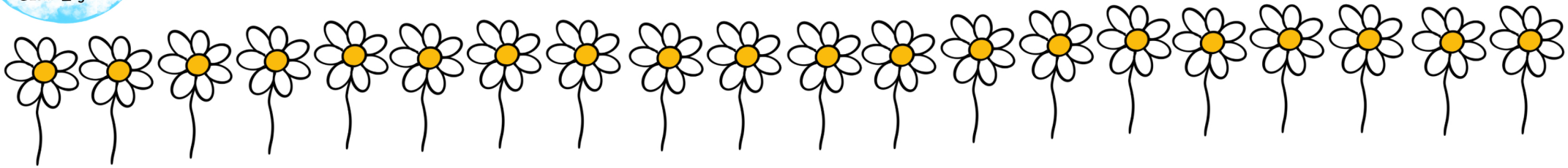

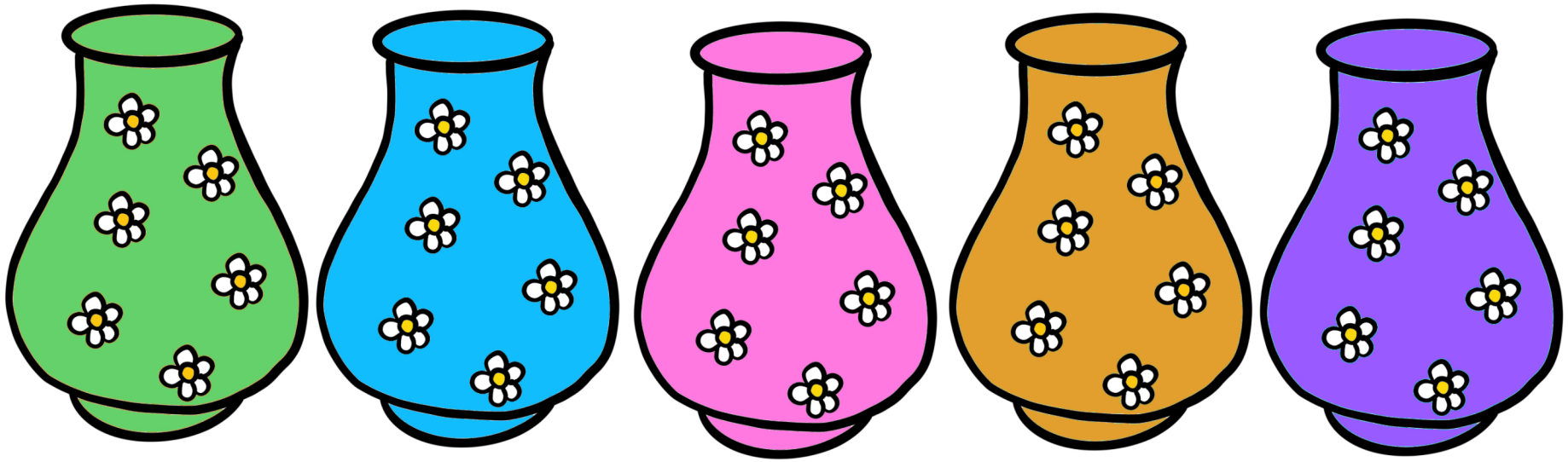

23

8 çiçeği 2 çocuğa eşit olarak paylaştıralım.

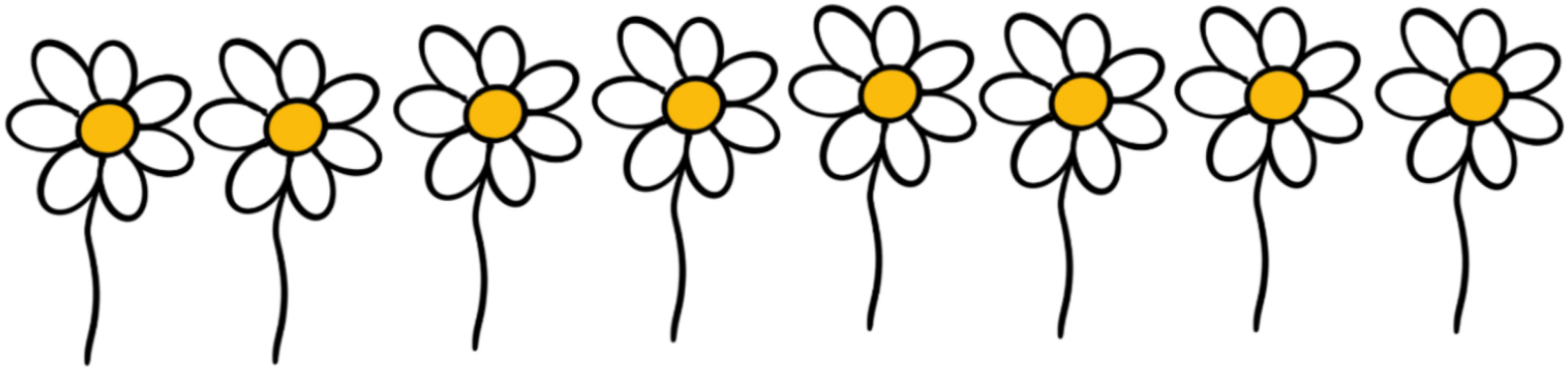

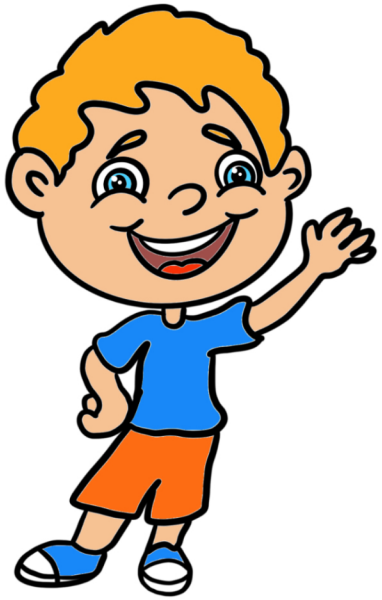

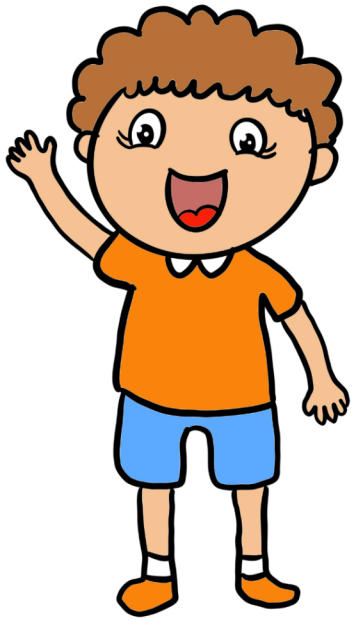

www.zehra-ogretmen.com
PDF
PDF indir
@zehra_ogrtmn

12 çiçeği 4 çocuğa eşit olarak paylaştıralım.

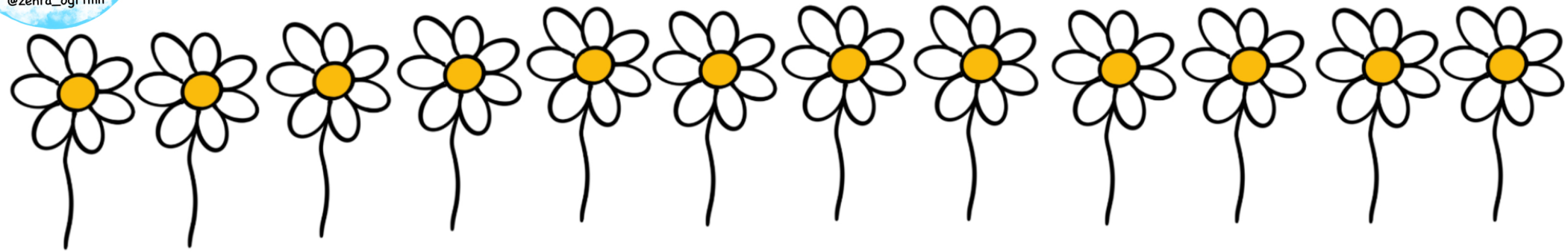

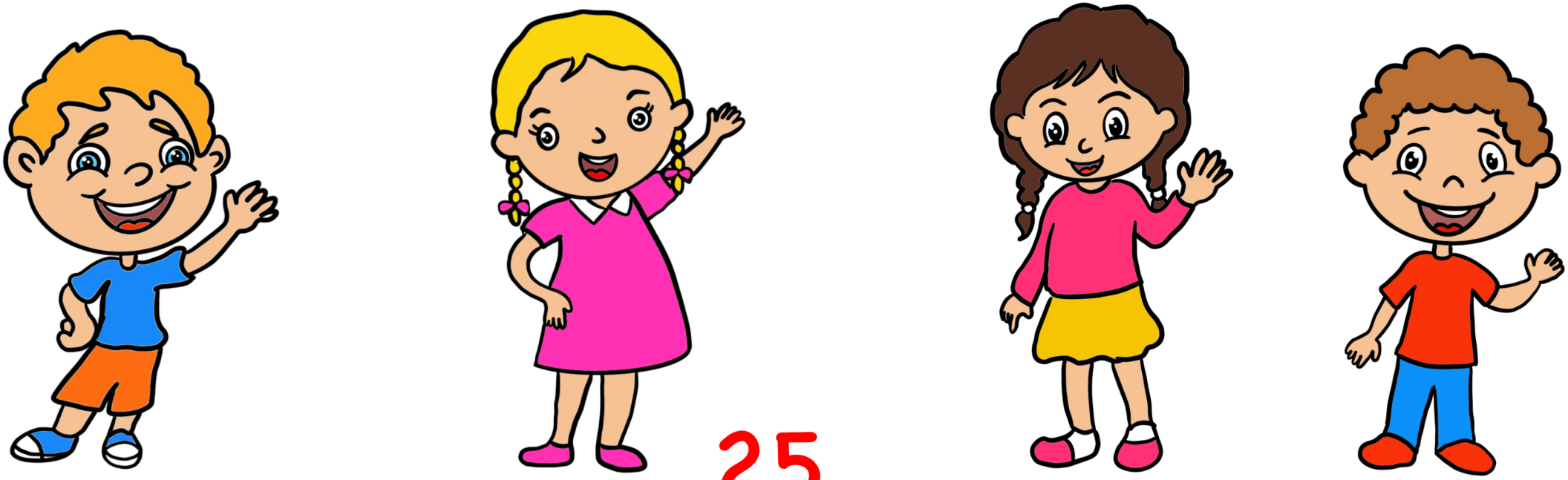

25

9 çiçeği 3 çocuğa eşit olarak paylaştıralım.

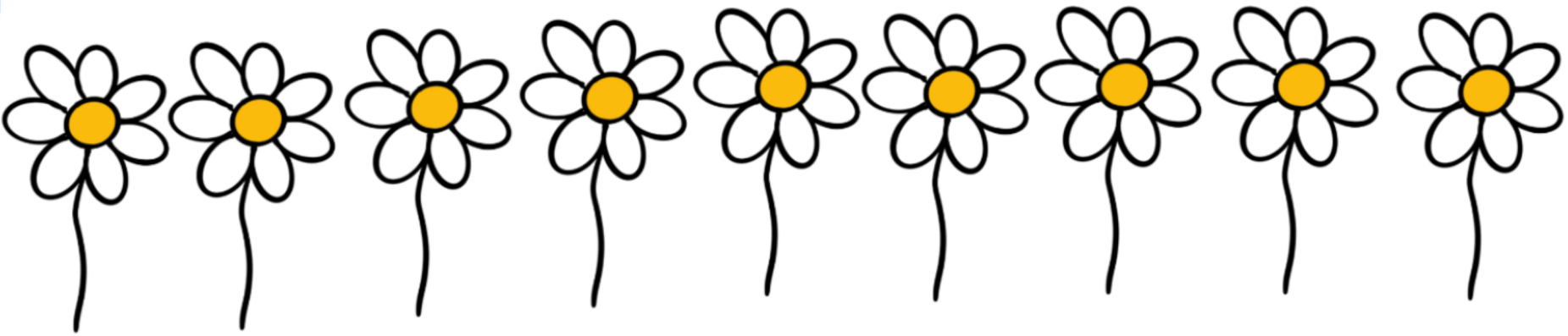

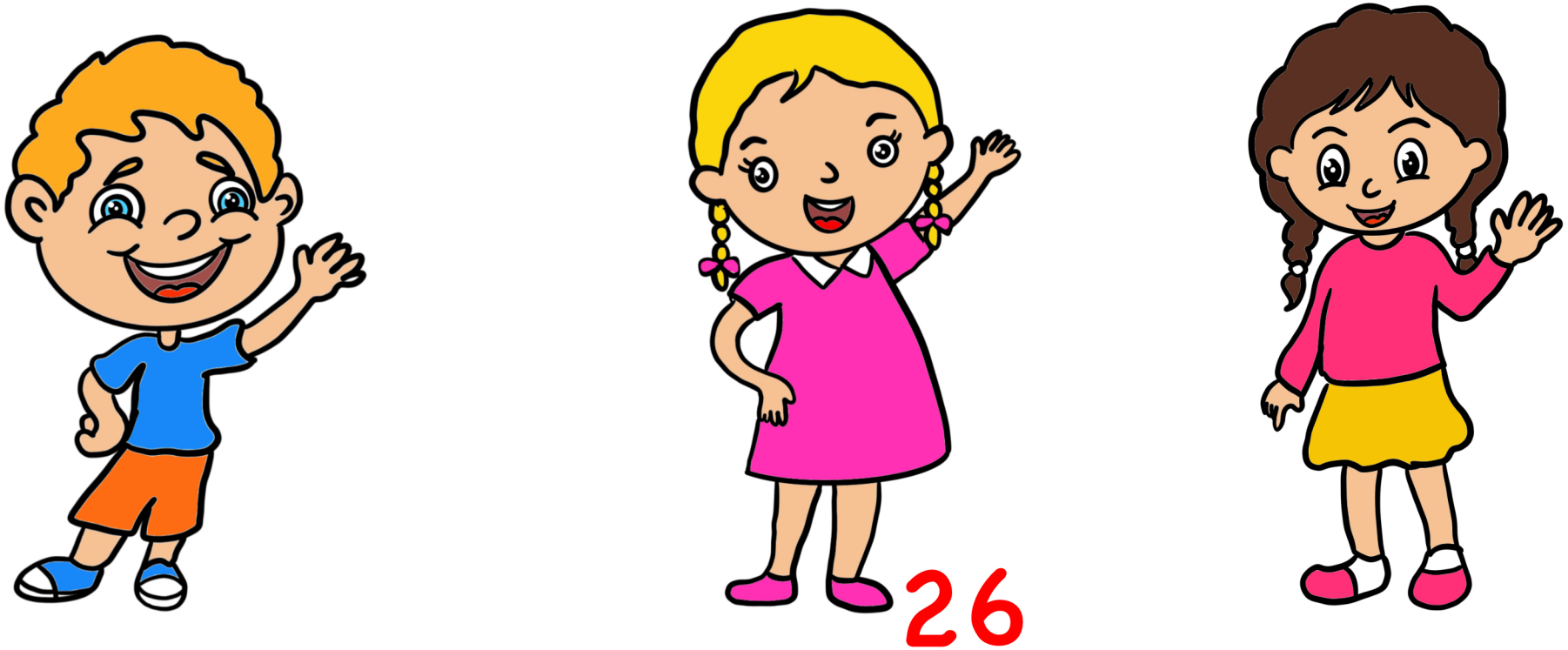

Gruplara Ayıralım

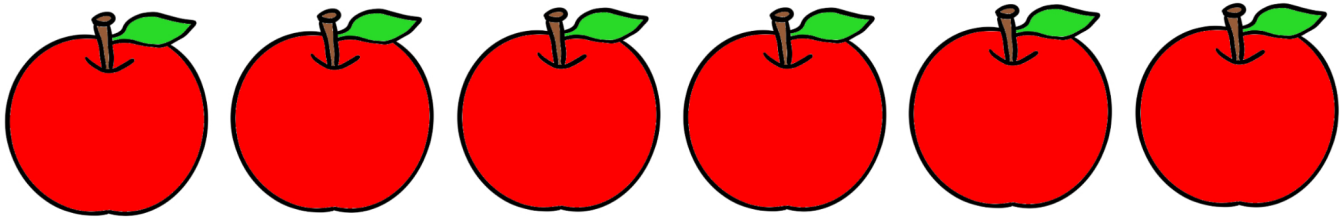

..... elma ikişer gruplandırılırsa ..... grup oluşur.

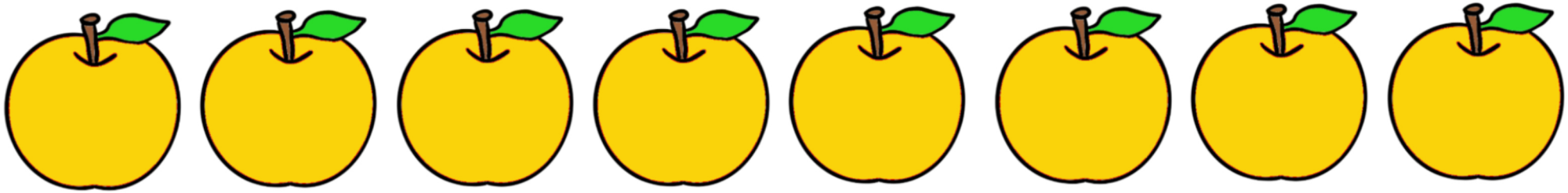

..... elma dörder gruplandırılırsa ..... grup oluşur.

1

www.zehra-ogretmen.com
PDF
PDF indir
@zehra_ogrtmn

Gruplara Ayıralım

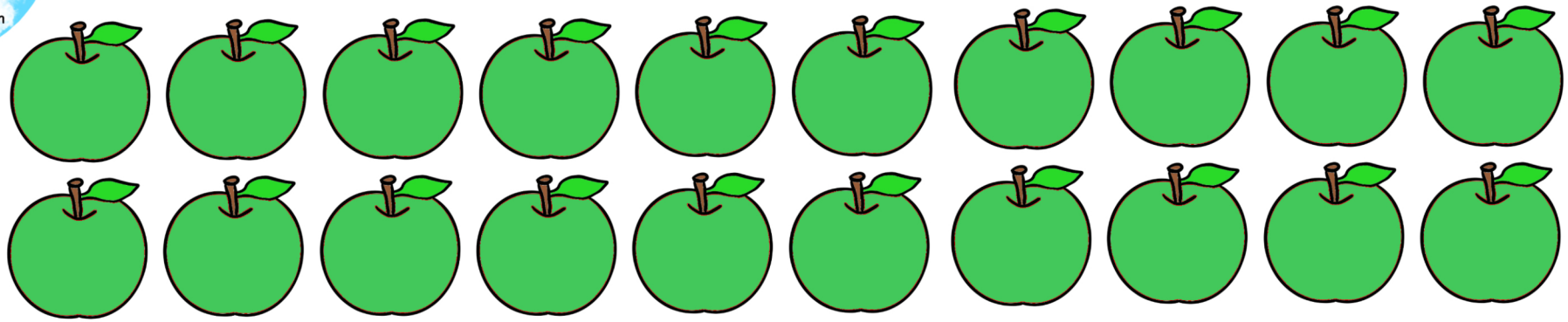

..... elma beşer gruplandırılırsa ..... grup oluşur.

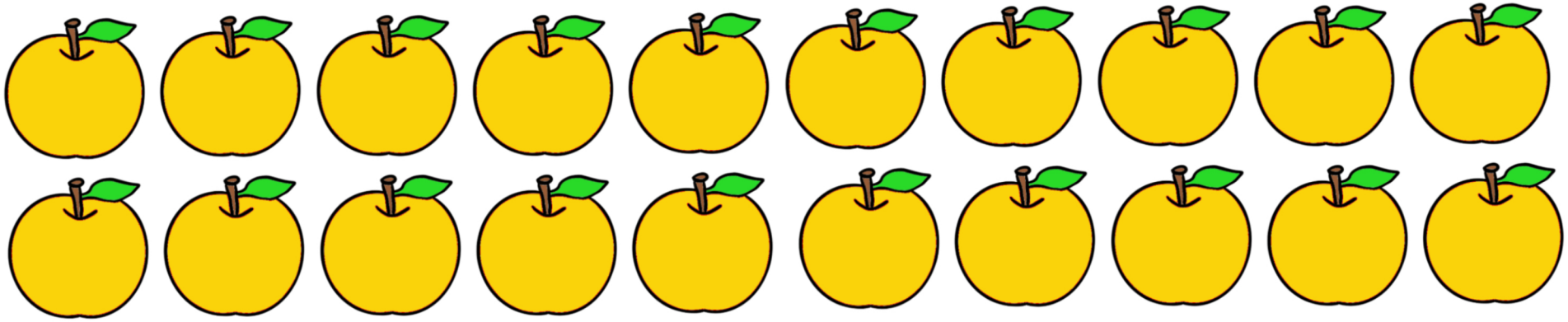

..... elma dörder gruplandırılırsa ..... grup oluşur.

2

Gruplara Ayıralım

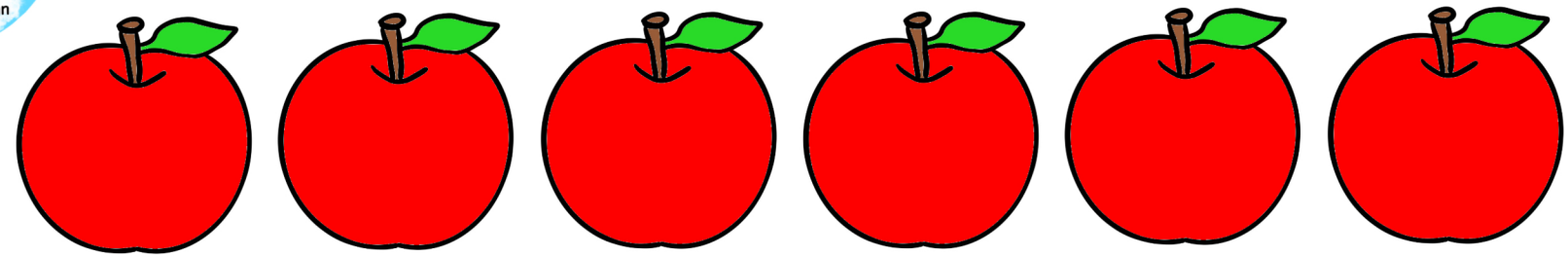

..... elma ikişer gruplandırılırsa ..... grup oluşur.

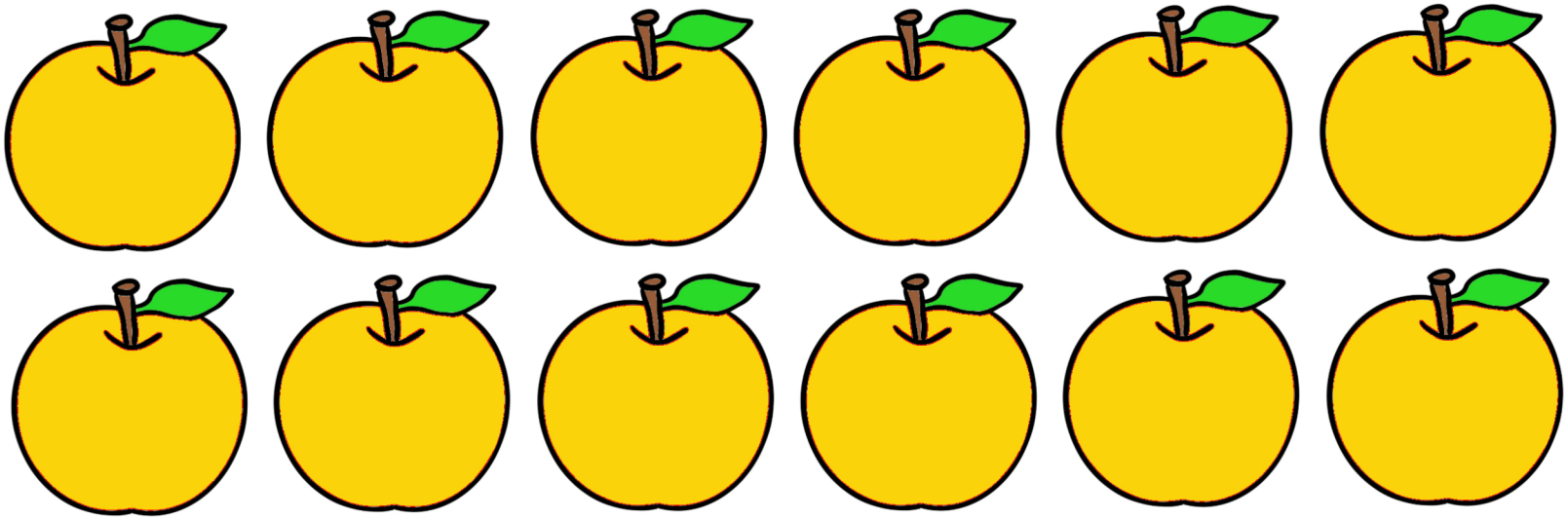

..... elma dörder gruplandırılırsa ..... grup oluşur.

3

www.zehra-ogretmen.com
PDF
PDF indir
@zehra_ogrtmn

Gruplara Ayıralım

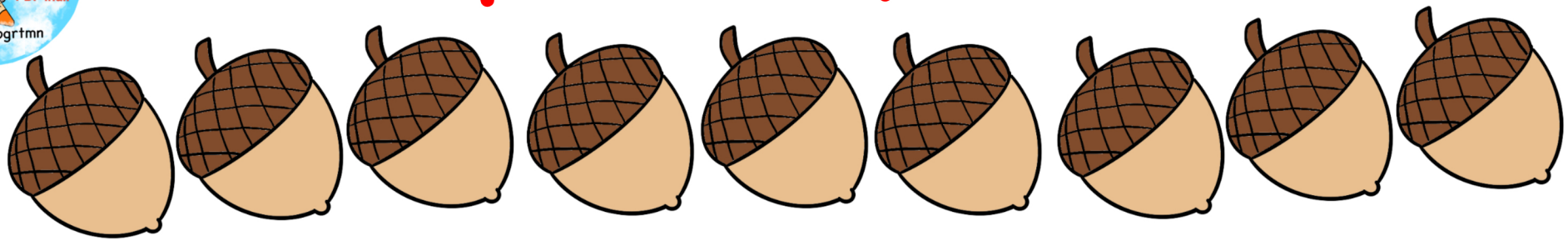

..... palamut üçer gruplandırılırsa ..... grup oluşur.

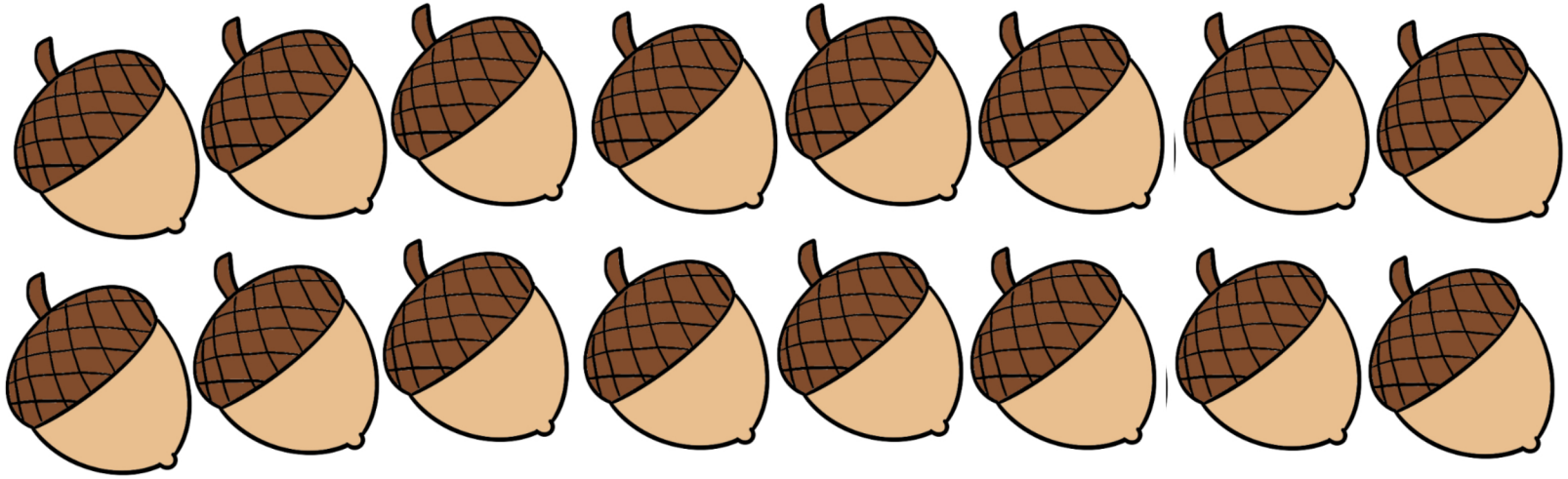

..... palamut dörder gruplandırılırsa ..... grup oluşur.

Gruplara Ayıralım

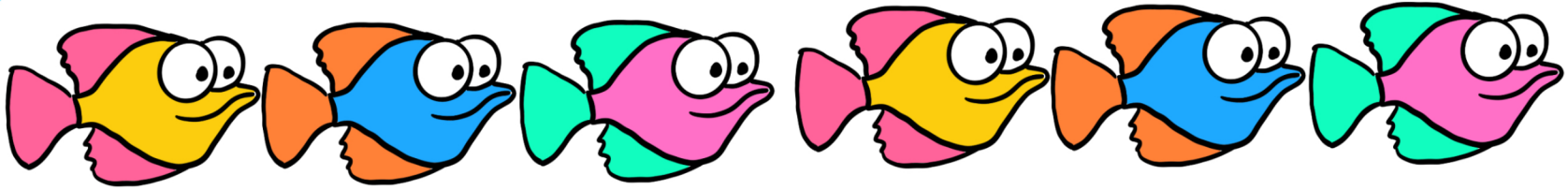

..... balık ikişer gruplandırılırsa ..... grup oluşur.

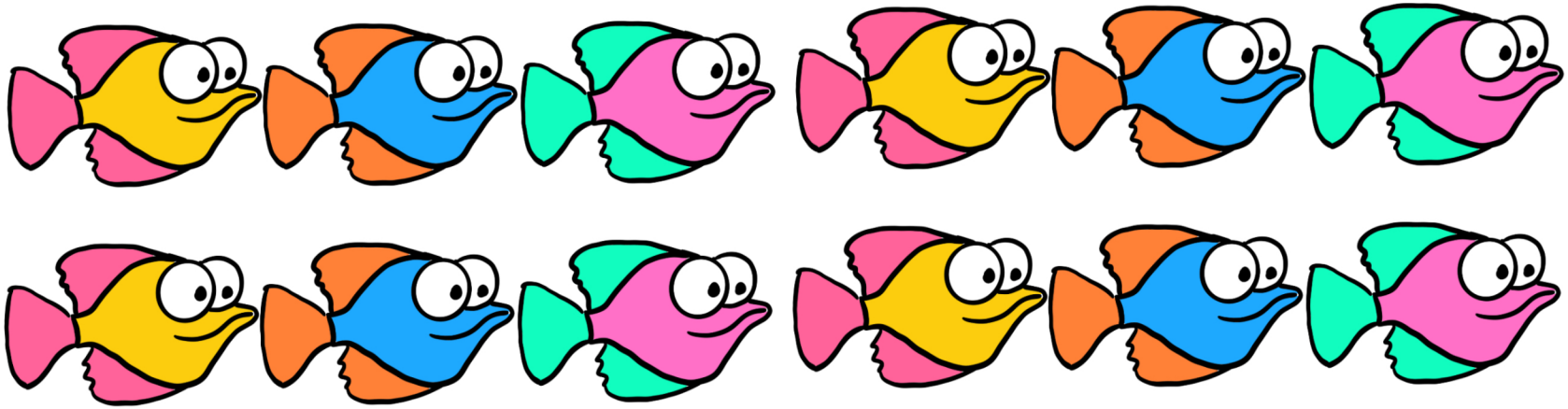

..... balık ikişer gruplandırılırsa ..... grup oluşur.

Gruplara Ayıralım

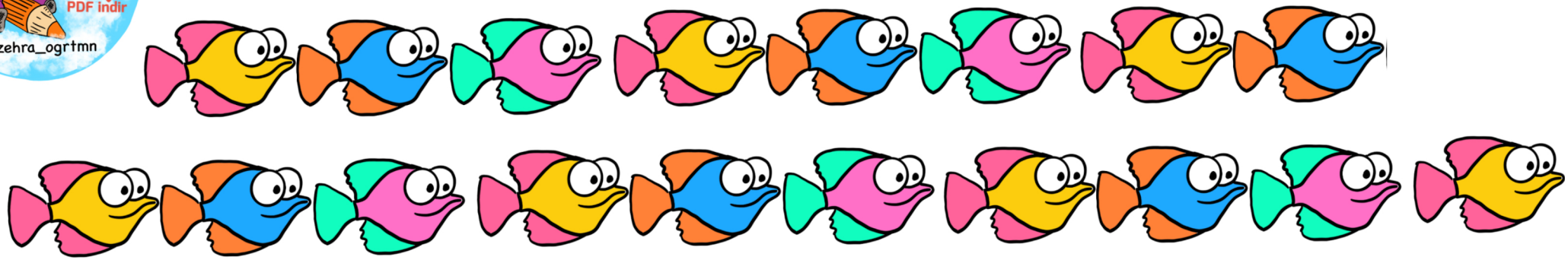

..... balık üçer gruplandırılırsa ..... grup oluşur.

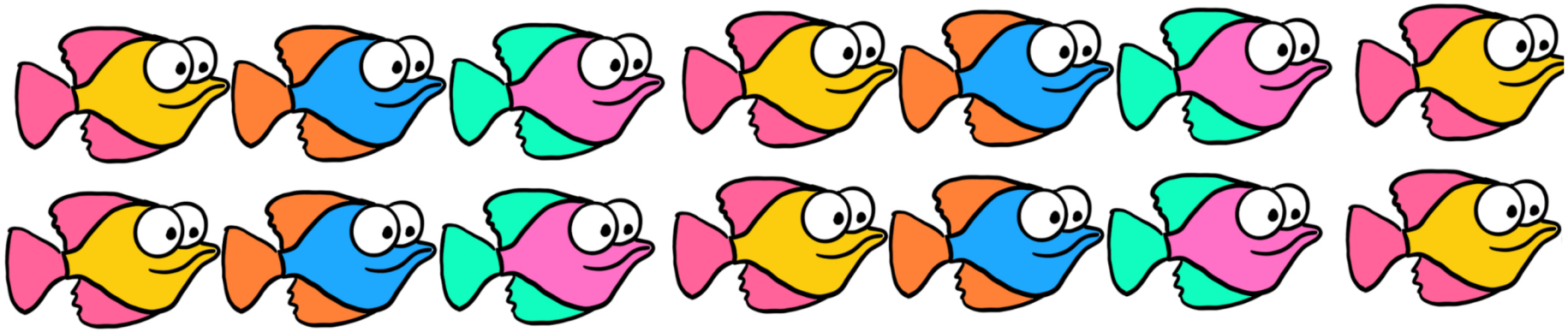

..... balık ikişer gruplandırılırsa ..... grup oluşur.

www.zehra-ogretmen.com
PDF
PDF indir
@zehra_ogrtmn

Gruplara Ayıralım

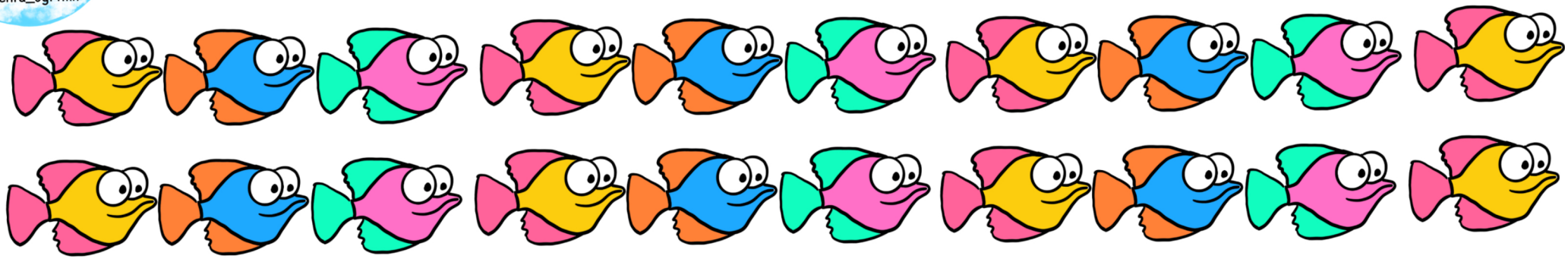

..... balık dörder gruplandırılırsa ..... grup oluşur.

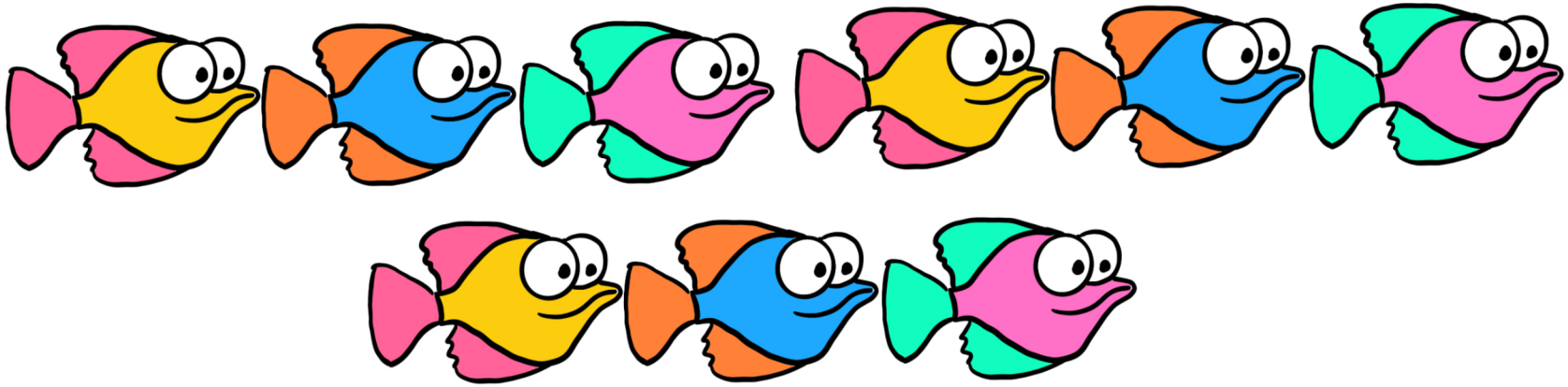

..... balık üçer gruplandırılırsa ..... grup oluşur.