BÖLME İŞLEMİNİ ÖĞRENİYORUZ

BÖLÜNEN

16

BÖLEN

4

16

BÖLÜM

4

KALAN

00

PAYLAŞIM YAPARAK BULALIM

1.Kişi 2.Kişi 3.Kişi 4.Kişi 5.Kişi

RİTMİK SAYARAK BULALIM

4 8 12 16

ÇIKARMA YAPARAK BULALIM

16 - 4 = 12

12 - 4 = 8

8 - 4 = 4

4 - 4 = 0

..... - ..... = ...

SEMBOL KULLANARAK BULALIM

16 ÷ 4 = 4

@zehra_ogrtmn

BÖLME İŞLEMİNİ ÖĞRENİYORUZ

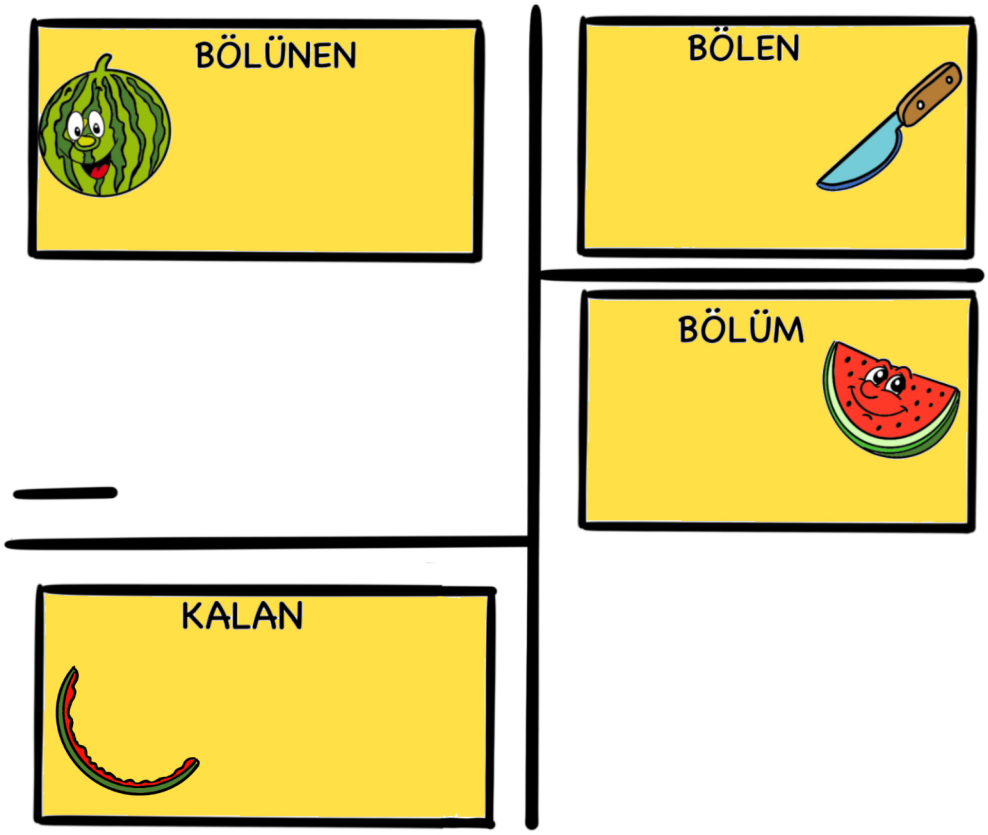

PAYLAŞIM YAPARAK BULALIM

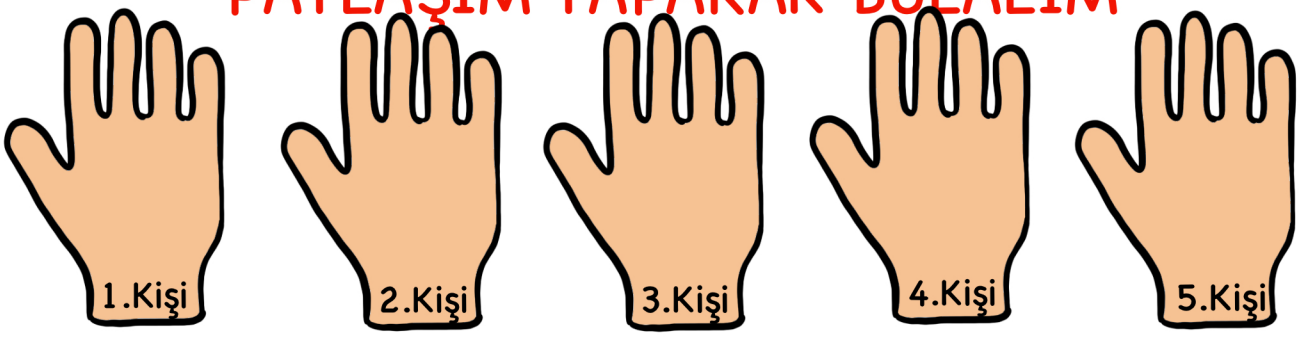

RİTMİK SAYARAK BULALIM

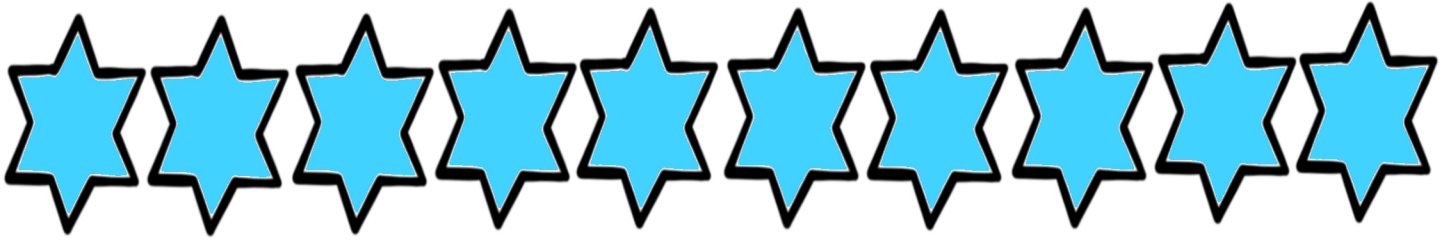

ÇIKARMA YAPARAK BULALIM

..... - ..... = ...

..... - ..... = ...

..... - ..... = ...

..... - ..... = ...

..... - ..... = ...

SEMBOL KULLANARAK BULALIM

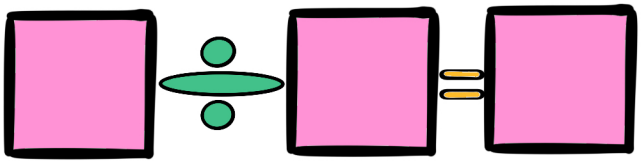

@zehra_ogrtmn

BÖLME İŞLEMİNİ ÖĞRENİYORUZ

BÖLÜNEN

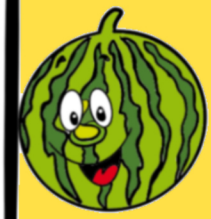

BÖLEN

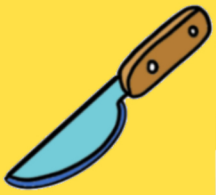

BÖLÜM

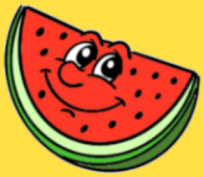

KALAN

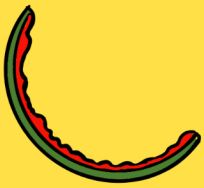

RİTMİK SAYARAK BULALIM

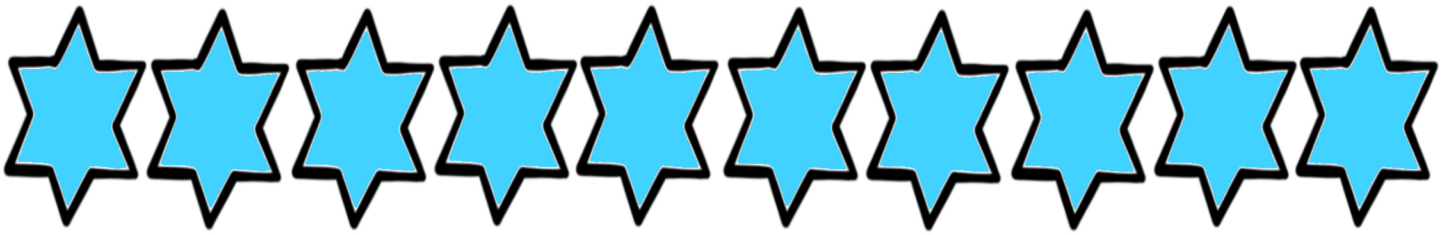

SEMBOL KULLANARAK BULALIM

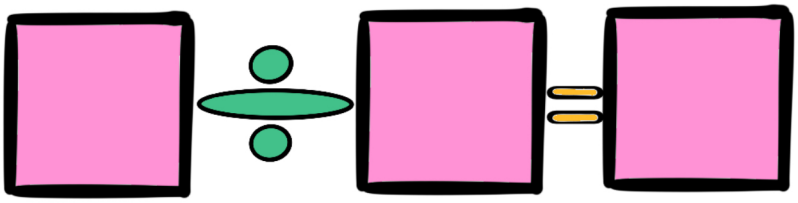

@zehra_ogrtmn

BÖLME İŞLEMİNİ ÖĞRENİYORUZ

BÖLÜNEN

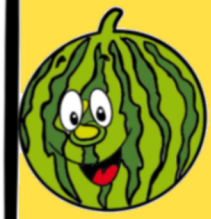

BÖLEN

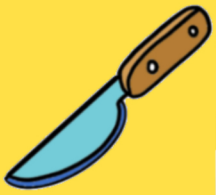

BÖLÜM

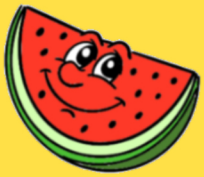

KALAN

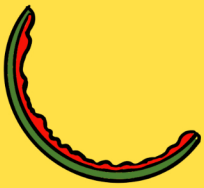

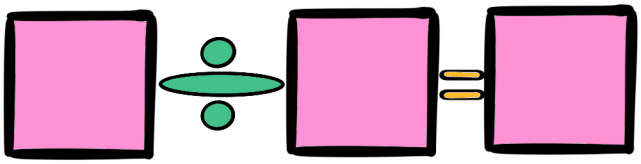

PAYLAŞIM YAPARAK BULALIM

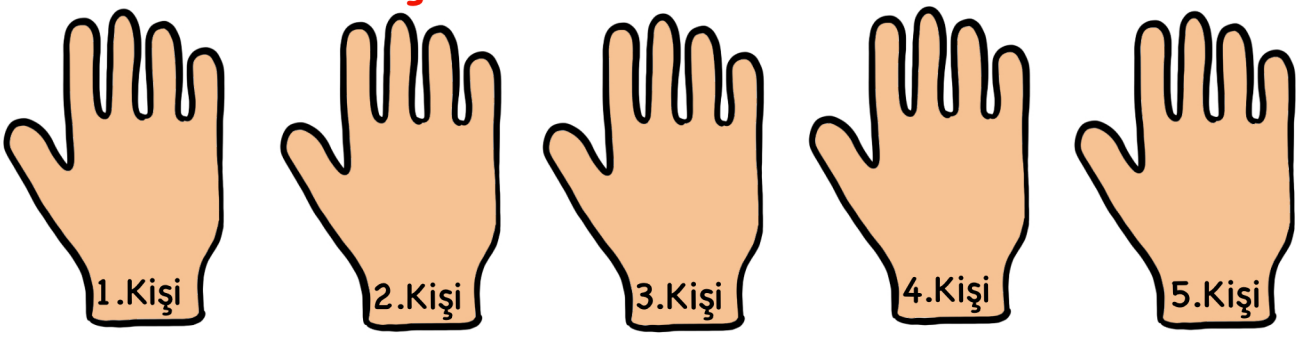

RİTMİK SAYARAK BULALIM

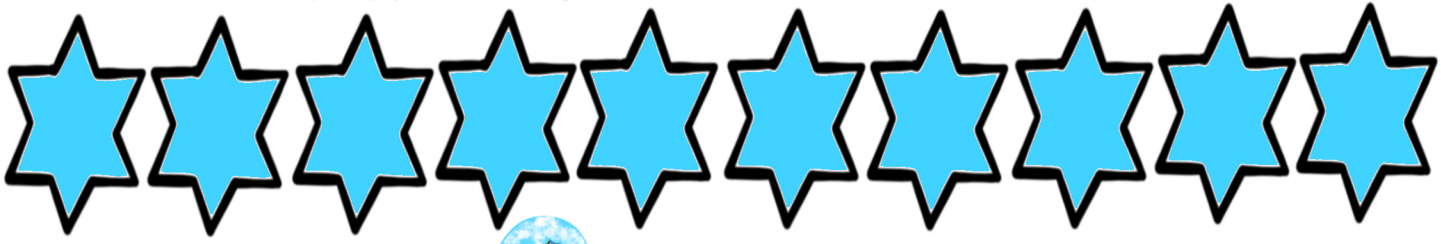

@zehra_ogrtmn

BÖLME İŞLEMİNİ ÖĞRENİYORUZ

BÖLÜNEN

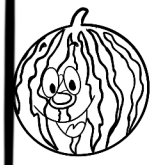

BÖLEN

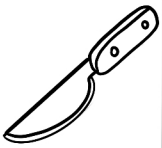

BÖLÜM

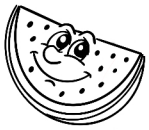

KALAN

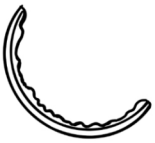

PAYLAŞIM YAPARAK BULALIM

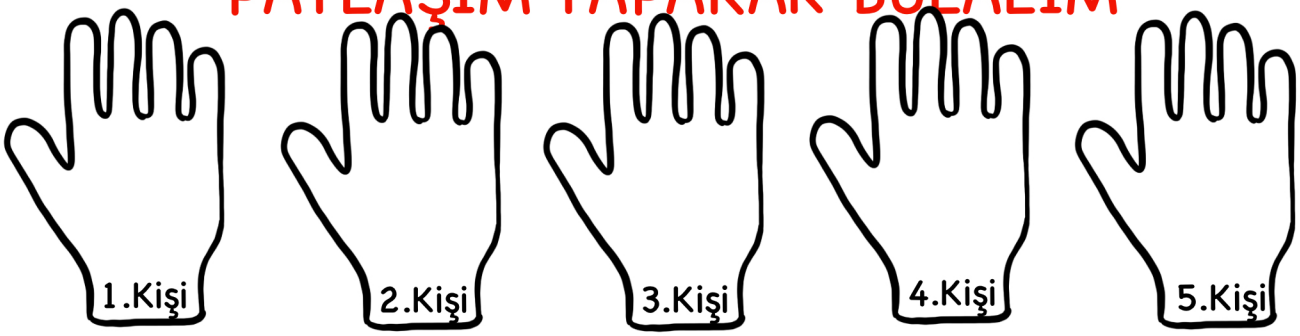

RİTMİK SAYARAK BULALIM

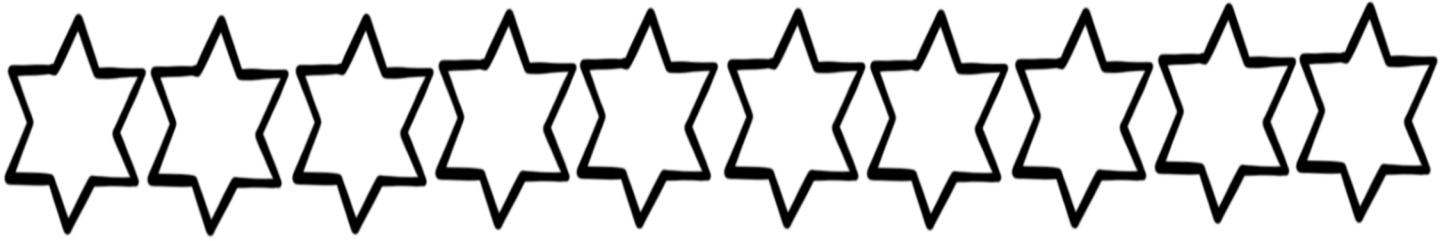

ÇIKARMA YAPARAK BULALIM

..... - ..... = ...

..... - ..... = ...

..... - ..... = ...

..... - ..... = ...

..... - ..... = ...

SEMBOL KULLANARAK BULALIM

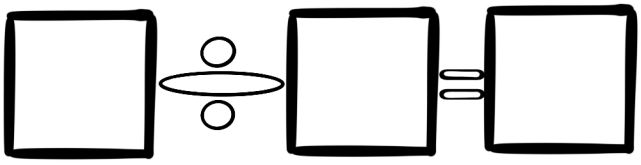

@zehra_ogrtmn

BÖLME İŞLEMİNİ ÖĞRENİYORUZ

BÖLÜNEN

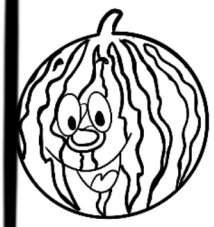

BÖLEN

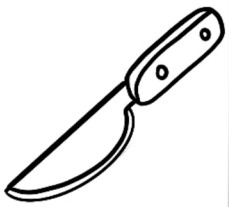

BÖLÜM

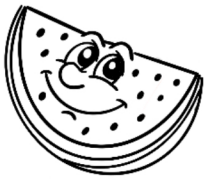

KALAN

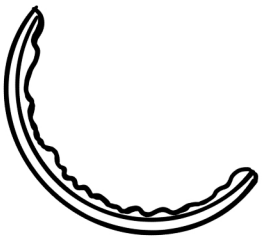

RİTMİK SAYARAK BULALIM

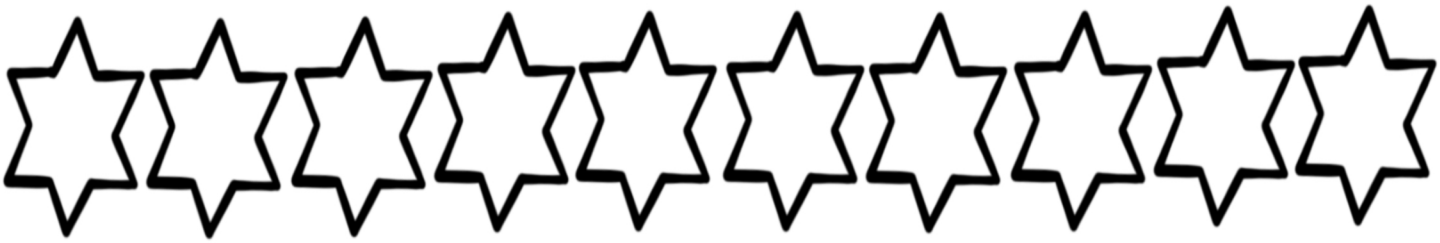

SEMBOL KULLANARAK BULALIM

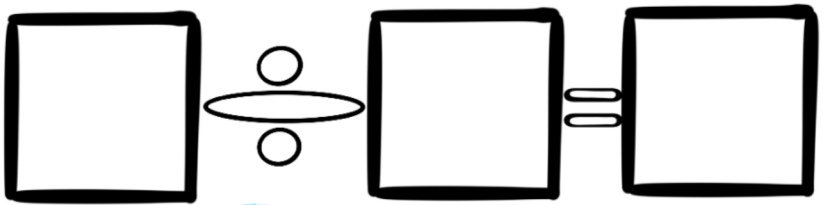

@zehra_ogrtmn

BÖLME İŞLEMİNİ ÖĞRENİYORUZ

BÖLÜNEN

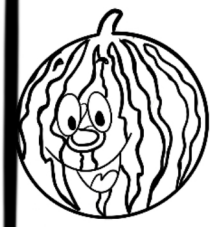

BÖLEN

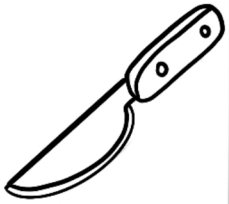

BÖLÜM

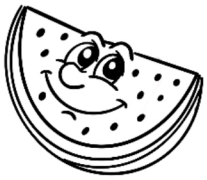

KALAN

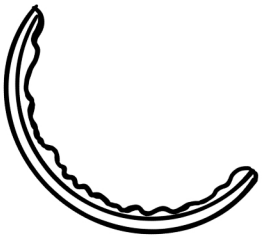

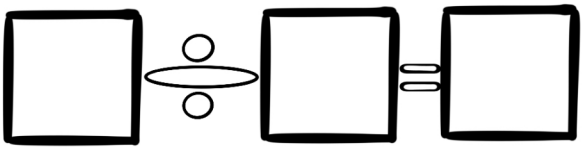

PAYLAŞIM YAPARAK BULALIM

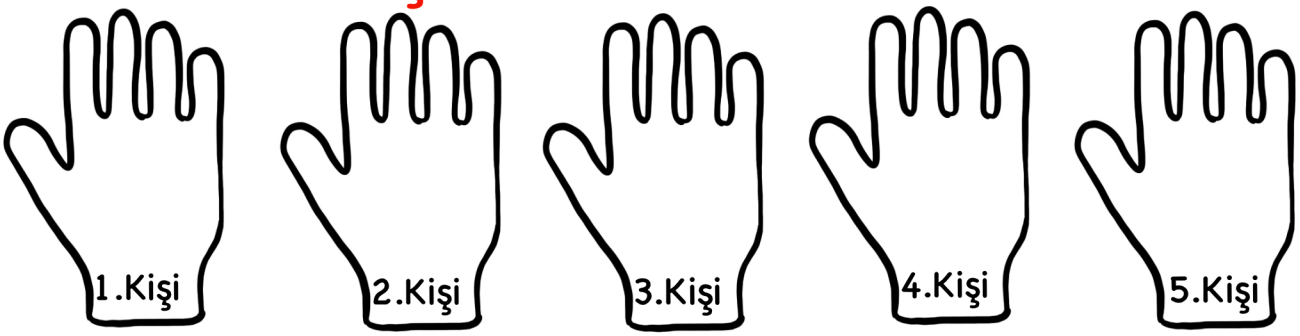

RİTMİK SAYARAK BULALIM

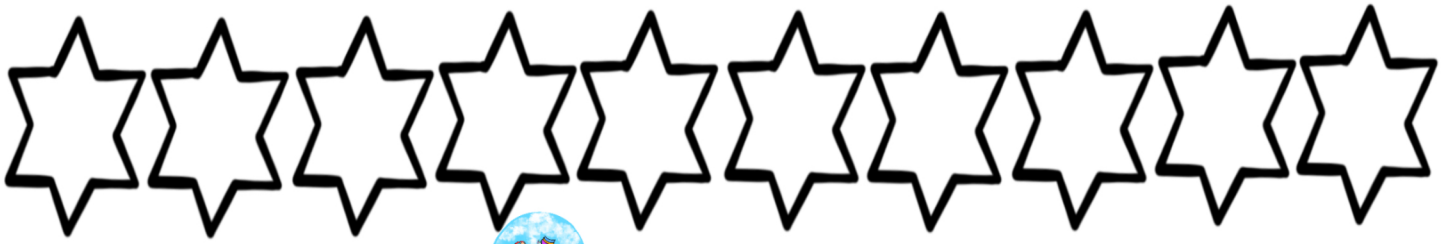

@zehra_ogrtmn